# Working with Time

## Higher Ability

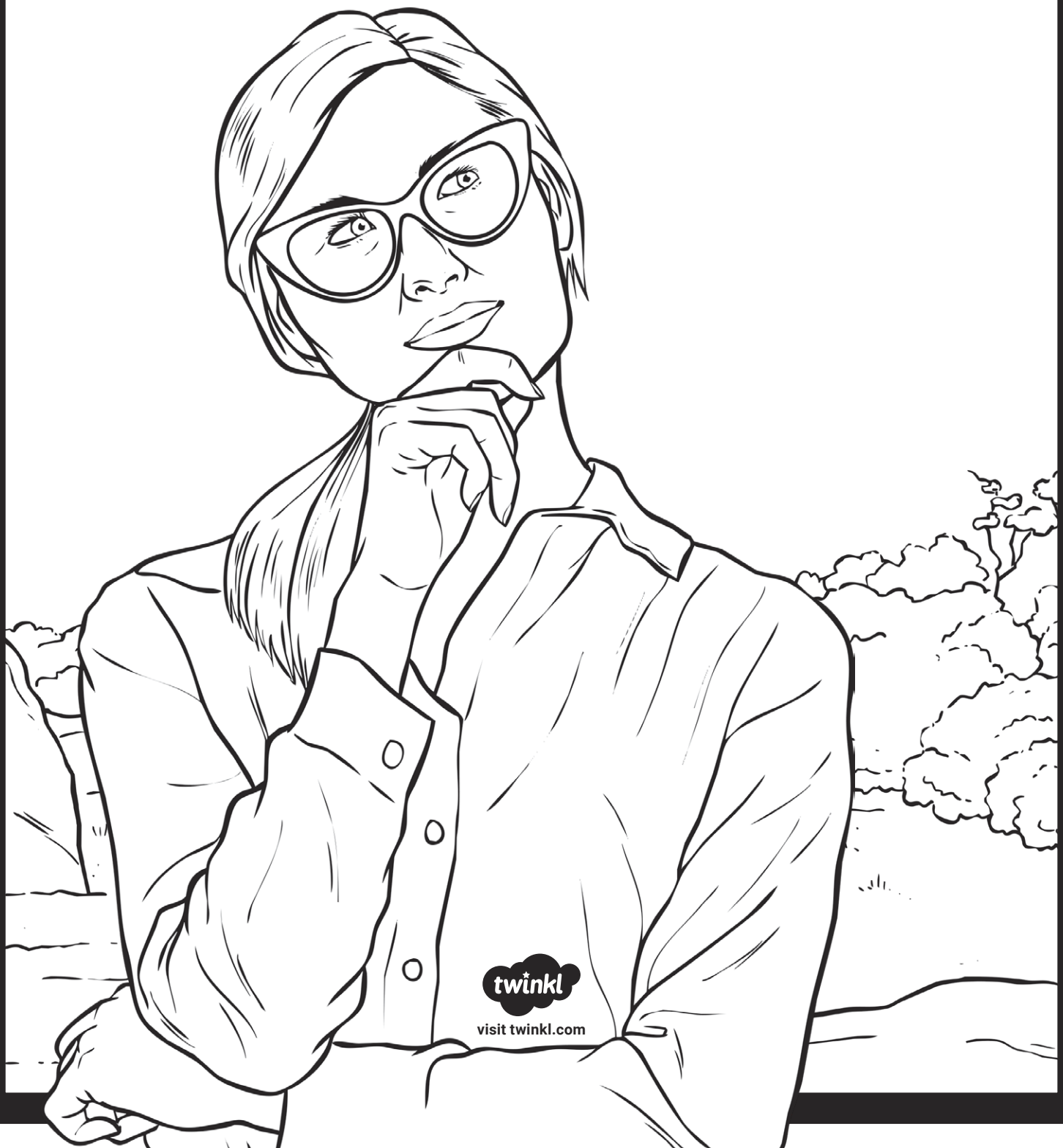

visit twinkl.com

# Read, Write and Compare the Time: Before and After

Read the clock and work out the time before or after. Write your answer in 24-hour format.

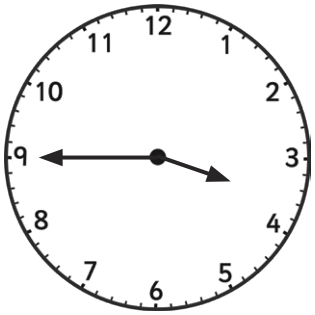

Twenty minutes after

_____

_____

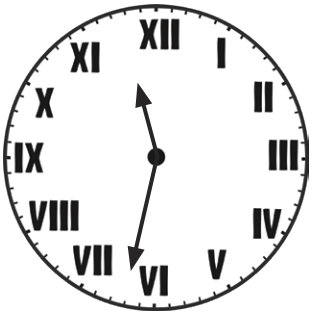

One hour and fifty minutes before

_____

_____

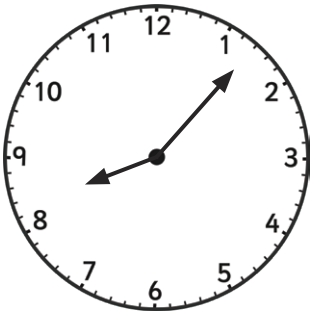

3 hours and 27 minutes after

_____

_____

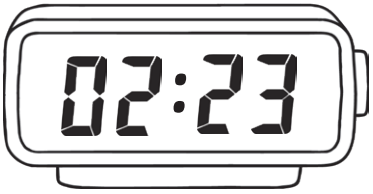


Ninety minutes before

_____

_____

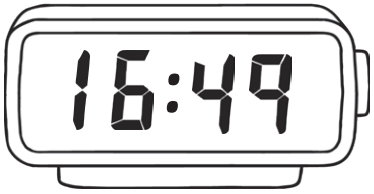


One hour and forty-two minutes after

_____

_____

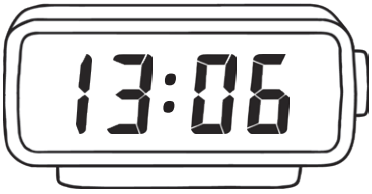


93 minutes before

_____

_____

Draw or write the time on the clock.

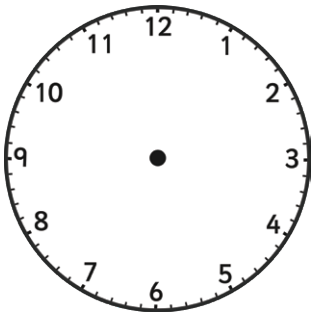


Twenty minutes after 14:52

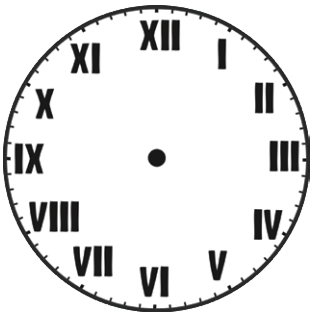


One hour and twenty minutes before 5:19 a.m.

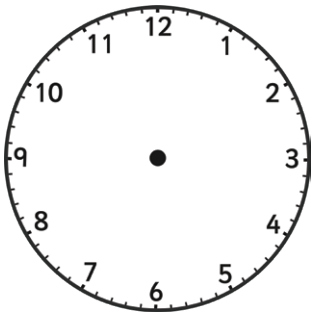


5 hours and 40 minutes after 19:44

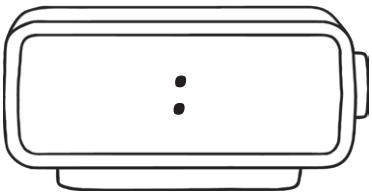

Eighty minutes before 10:15 a.m.

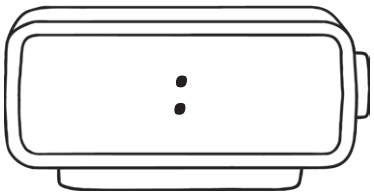

Two hours and forty-six minutes before 20:04

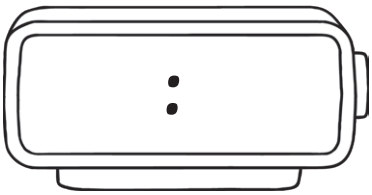

104 minutes after 22:42

# Read, Write and Compare the Time: What's the Difference?

All clocks show the time on the same day unless indicated.

Write the difference between each pair of clocks in:

a) hours and minutes

b) minutes alone

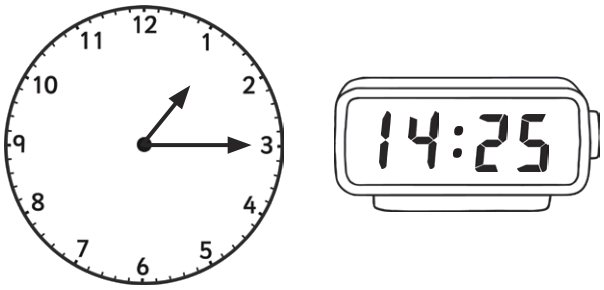

Afternoon

a) _____

b) _____

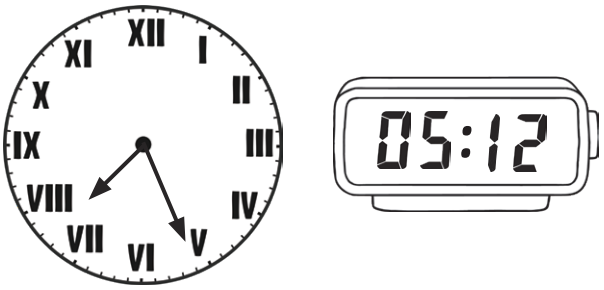

Morning

a) _____

b) _____

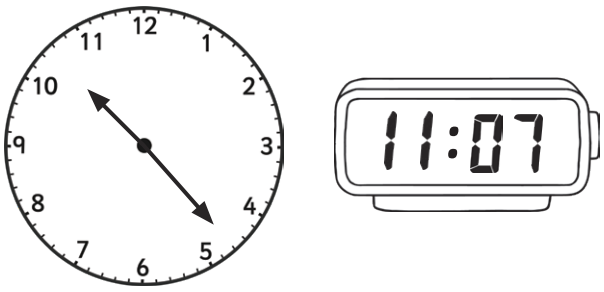

Morning

a) _____

b) _____

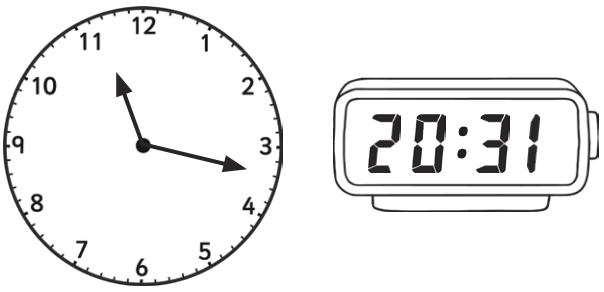

Evening

a) _____

b) _____

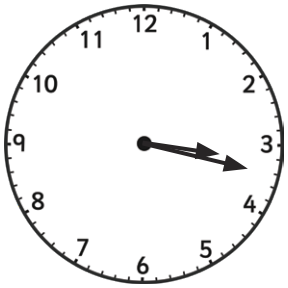

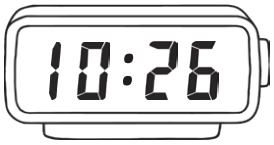


Afternoon

a) _____

b) _____

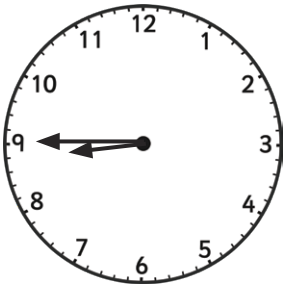

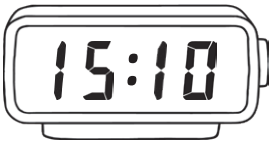


Morning

a) _____

b) _____

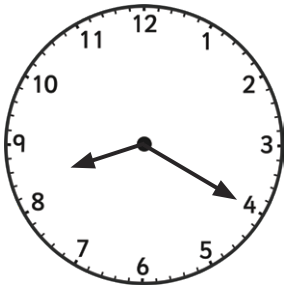

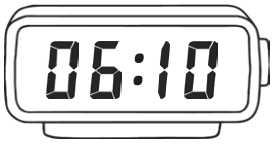


The next day

Evening

a) _____

b) _____

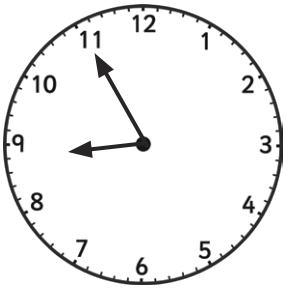

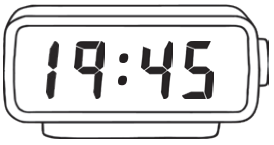


The previous day

Morning

a) _____

b) _____

# Read, Write and Compare the Time: Before and After Answers

Read the clock and work out the time before or after. Write your answer in 24-hour format.

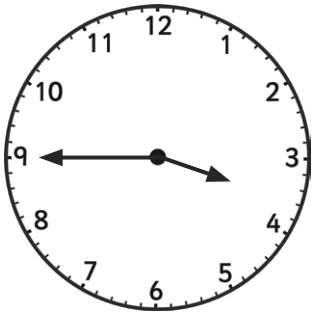

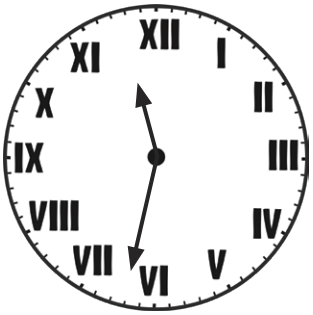

Twenty minutes after

**04:05 or 16:05**

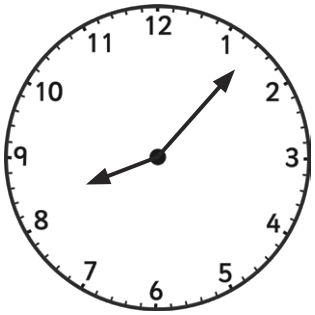

One hour and fifty minutes before

**09:42 or 21:42**

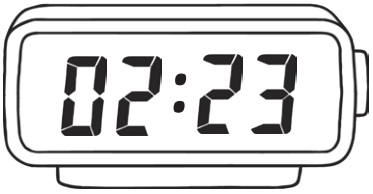

3 hours and 27 minutes after

**11:34 or 23:34**

Ninety minutes before

**00:53**

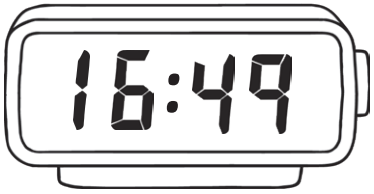


One hour and forty-two minutes after

**18:31**

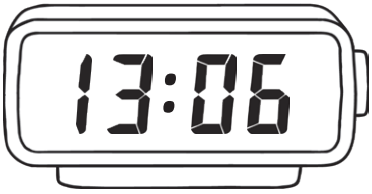


93 minutes before

**11:33**

# Read, Write and Compare the Time: Before and After Answers

Draw or write the time on the clock.

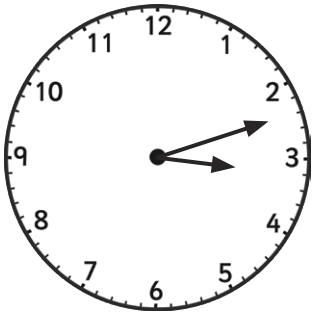

Twenty minutes after 14:52

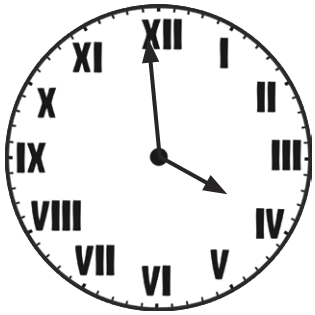

One hour and twenty minutes before 5:19 a.m.

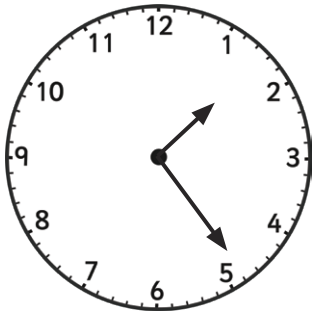

5 hours and 40 minutes after 19:44

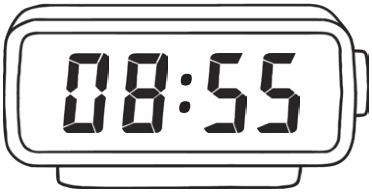


Eighty minutes before 10:15 a.m.

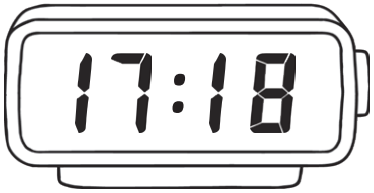


Two hours and forty-six minutes before 20:04

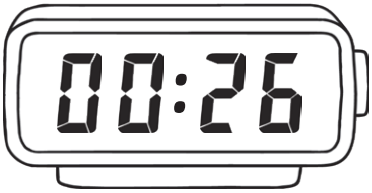


104 minutes after 22:42

# Read, Write and Compare the Time: What's the Difference? Answers

All clocks show the time on the same day unless indicated.

Write the difference between each pair of clocks in:

a) hours and minutes

b) minutes alone

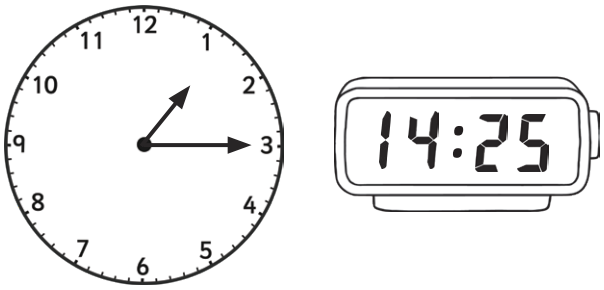

Afternoon

a) **1 hour 10 minutes**

b) **70 minutes**

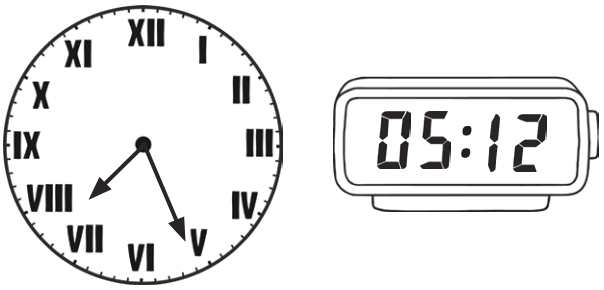

Morning

a) **2 hours 14 minutes**

b) **134 minutes**

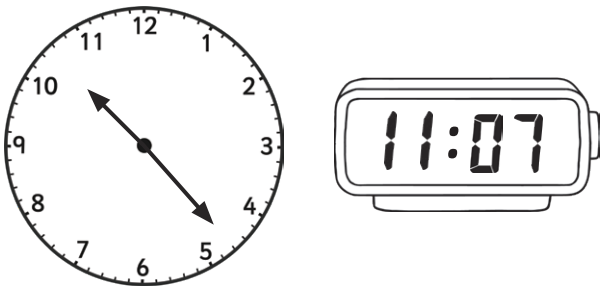

Morning

a) **44 minutes**

b) **44 minutes**

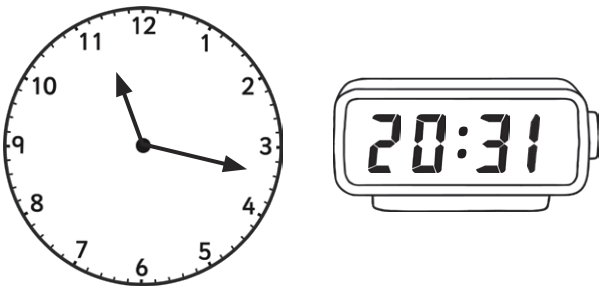

Evening

a) **2 hours 46 minutes**

b) **166 minutes**

# Read, Write and Compare the Time: What's the Difference? Answers

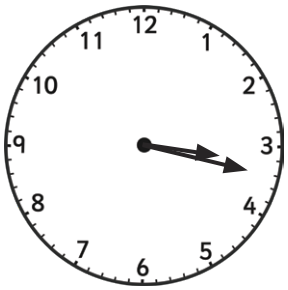

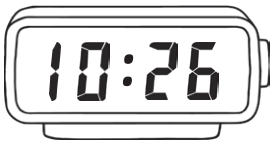


Afternoon

a) **4 hours 51 minutes**

b) **291 minutes**

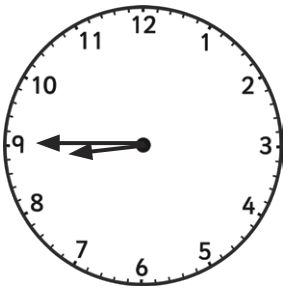

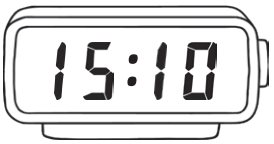


Morning

a) **6 hours 25 minutes**

b) **385 minutes**

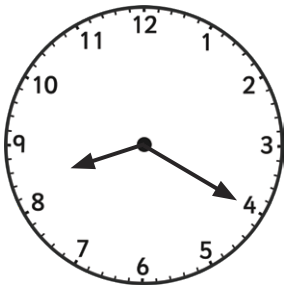

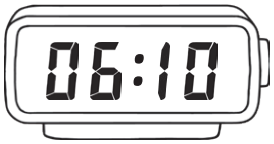


The next day

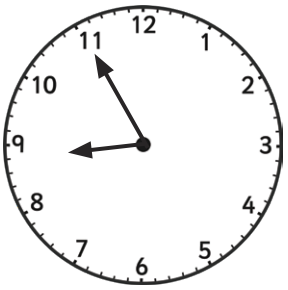

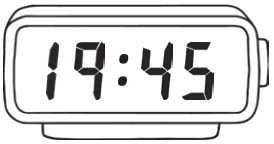

Evening

a) **9 hours 50 minutes**

b) **590 minutes**

The previous day

Morning

a) **13 hours 10 minutes**

b) **790 minutes**

# Tell the Time: Writing the Time

Write the time that is **1 hour before** the time on each clock.

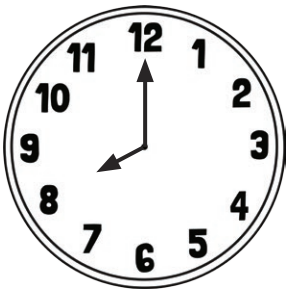

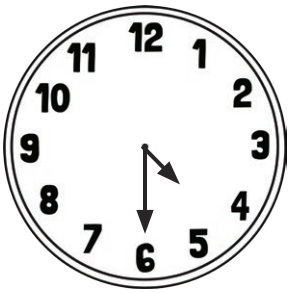

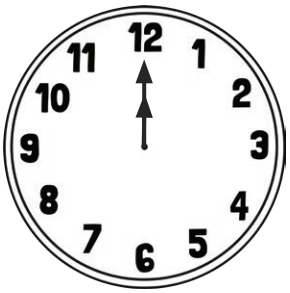

Write the time that is **1 hour after** the time on each clock.

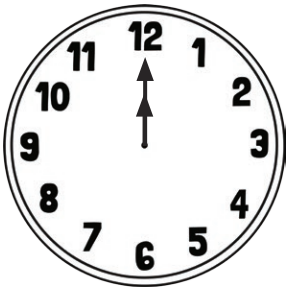

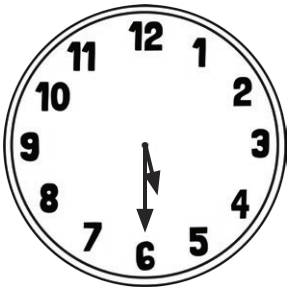

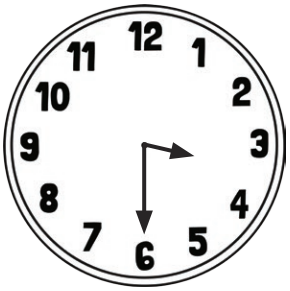

Write the time that is **2 hours before** the time on each clock.

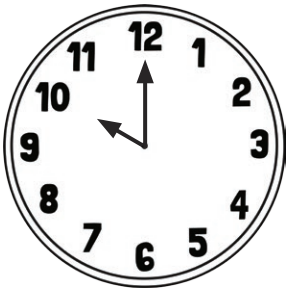

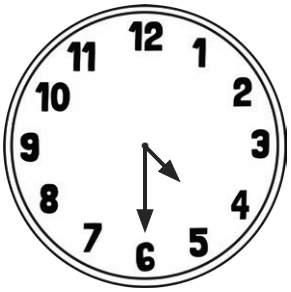

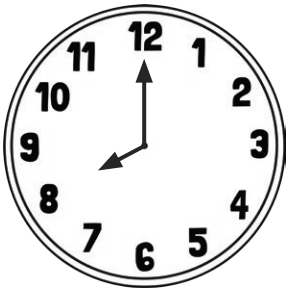

Write the time that is **2 hours after** the time on each clock.

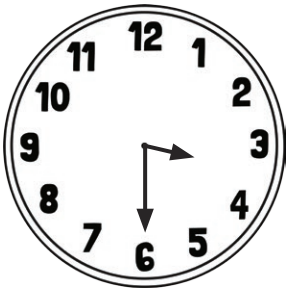

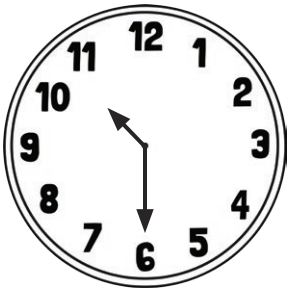

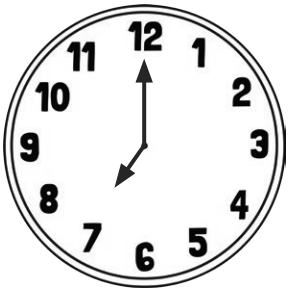

# Tell the Time: Drawing the Time

Draw the time on each clock that is **1 hour before** the given time.

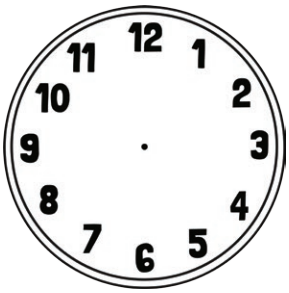

4 o'clock

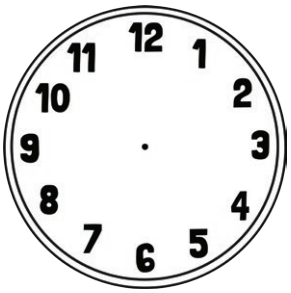

half past 1

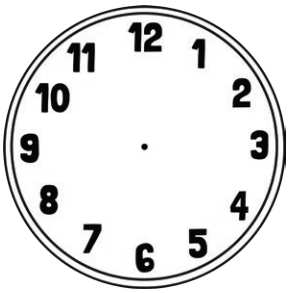

10 o'clock

Draw the time on each clock that is **1 hour after** the given time.

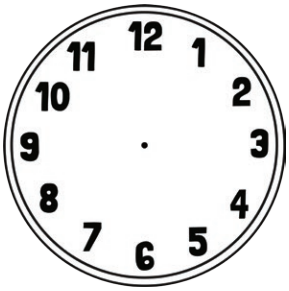

9 o'clock

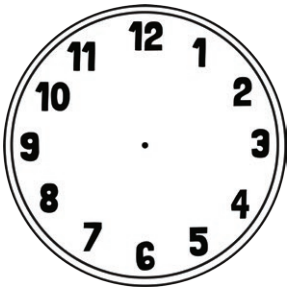

half past 2

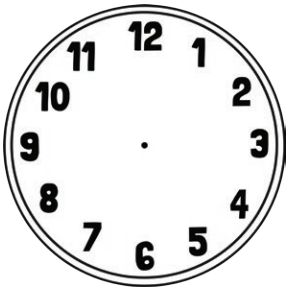

half past 11

Draw the time on each clock that is **2 hours before** the given time.

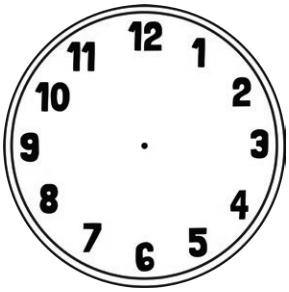

3 o'clock

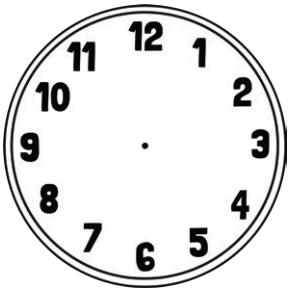

half past 12

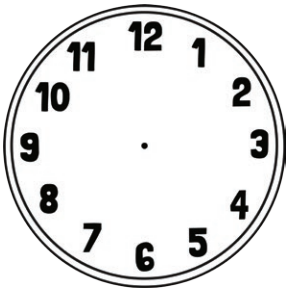

6 o'clock

Draw the time on each clock that is **2 hours after** the given time.

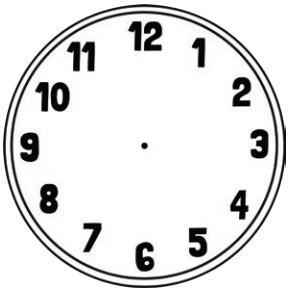

half past 7

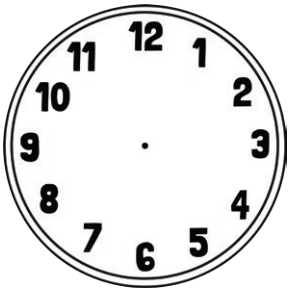

half past 5

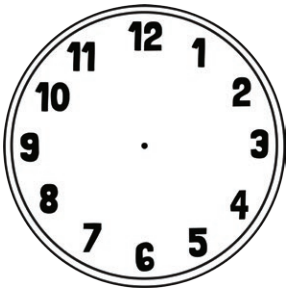

8 o'clock

# Writing the Time **Answers**

Write the time that is **1 hour before** the time on each clock.

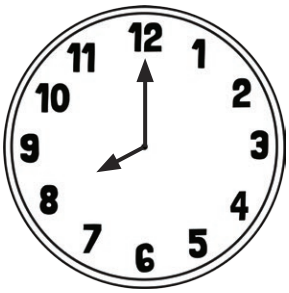

7 o'clock

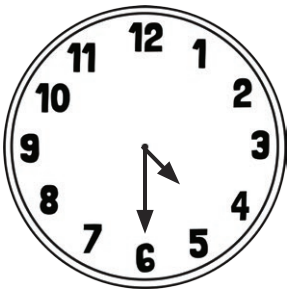

half past 3

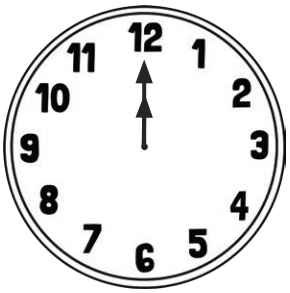

11 o'clock

Write the time that is **1 hour after** the time on each clock.

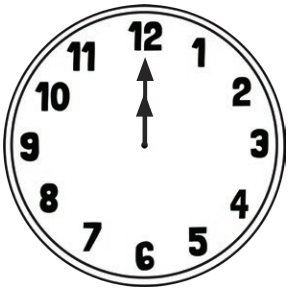

1 o'clock

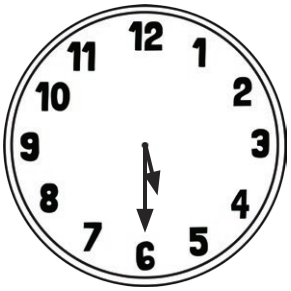

half past 6

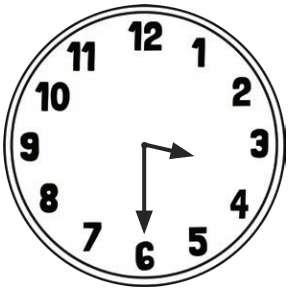

half past 4

Write the time that is **2 hours before** the time on each clock.

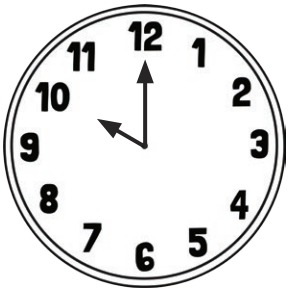

8 o'clock

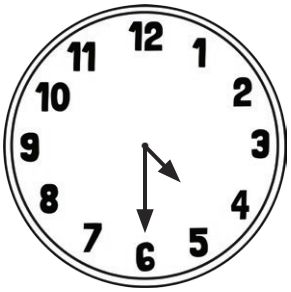

half past 2

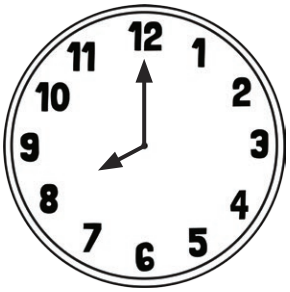

6 o'clock

Write the time that is **2 hours after** the time on each clock.

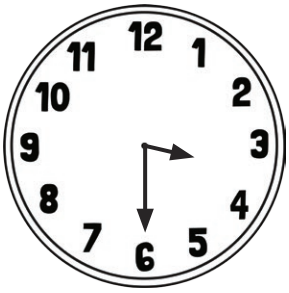

half past 5

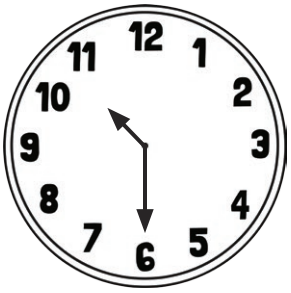

half past 12

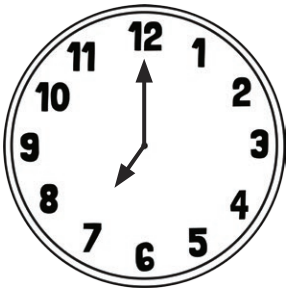

9 o'clock

# Drawing the Time **Answers**

Draw the time on each clock that is **1 hour before** the given time.

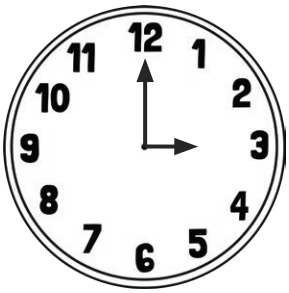

4 o'clock

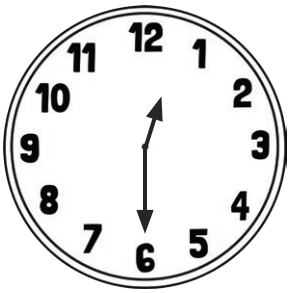

half past 1

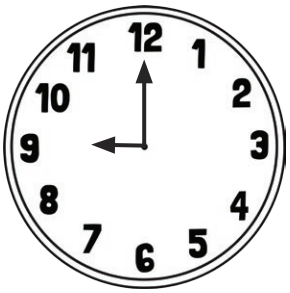

10 o'clock

Draw the time on each clock that is **1 hour after** the given time.

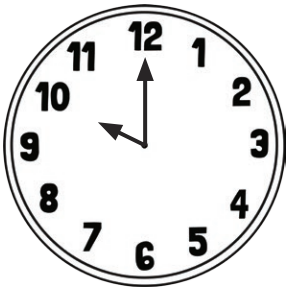

9 o'clock

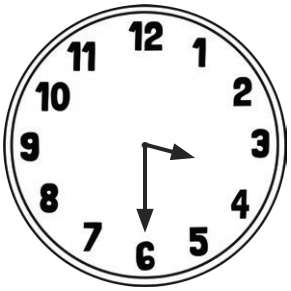

half past 2

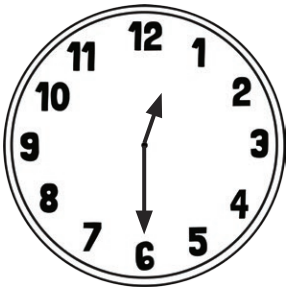

half past 11

Draw the time on each clock that is **2 hours before** the given time.

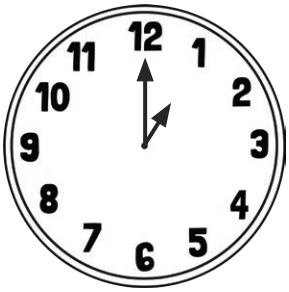

3 o'clock

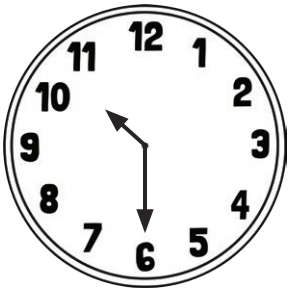

half past 12

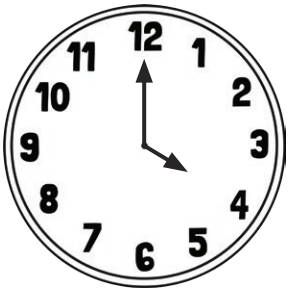

6 o'clock

Draw the time on each clock that is **2 hours after** the given time.

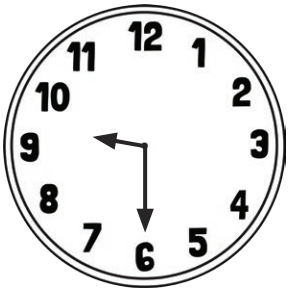

half past 7

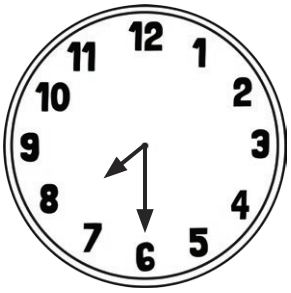

half past 5

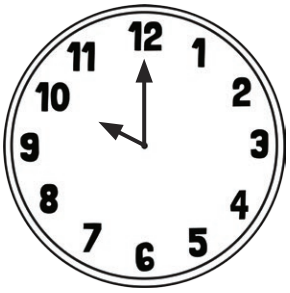

8 o'clock

# Tell the Time: Writing the Time

Write the time...

1 hour before

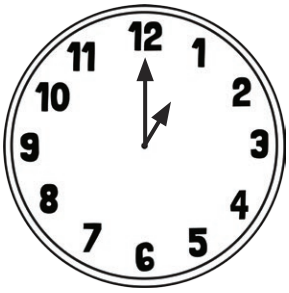

1 hour after

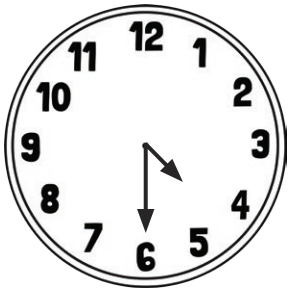

3 hours before

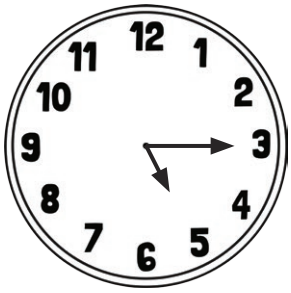

4 hours after

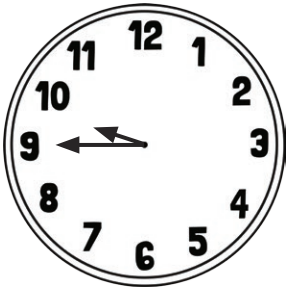

20 minutes before

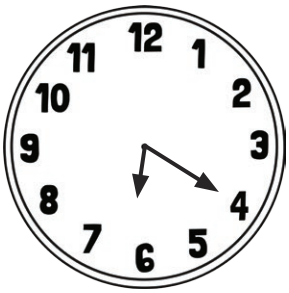

40 minutes after

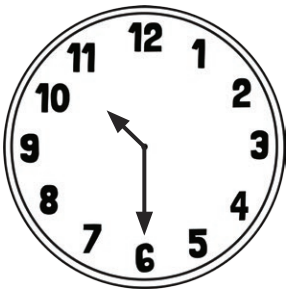

half an hour before

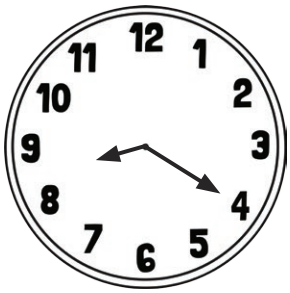

three quarters of an hour after

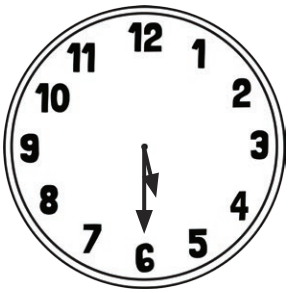

one hour and a half before

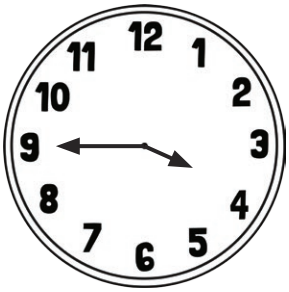

two and a half hours after

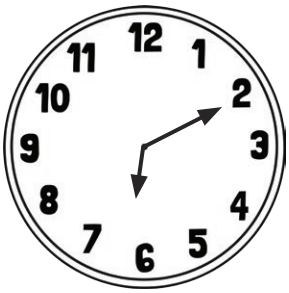

two hours, 40 minutes after

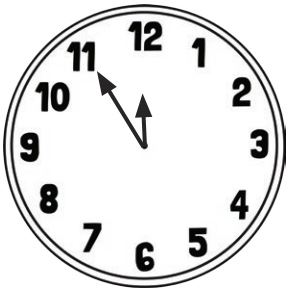

one hour fifty-five minutes before

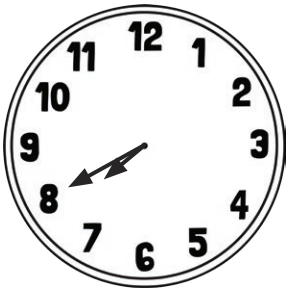

# Tell the Time: Drawing the Time

Draw the time...

1 hour before 4 o'clock

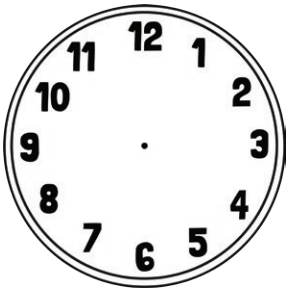

1 hour after half past 8

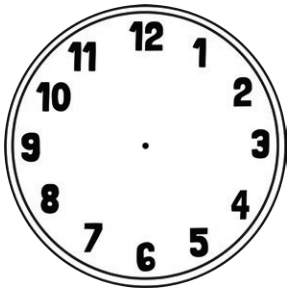

3 hours before quarter past 3

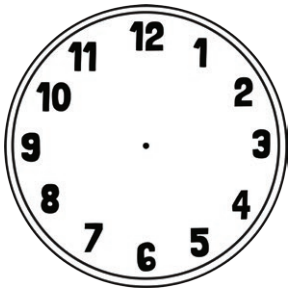

4 hours after quarter to 7

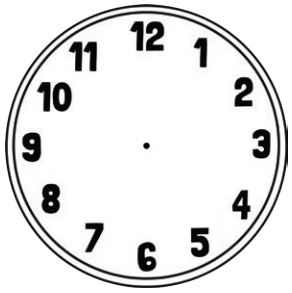

40 minutes before 5:40

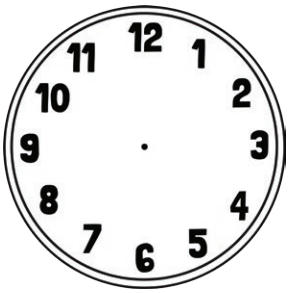

40 minutes after 2:05

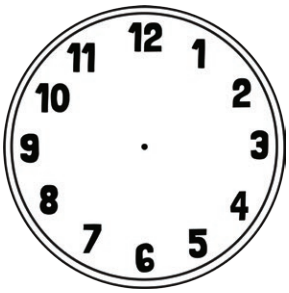

half an hour before 9:20

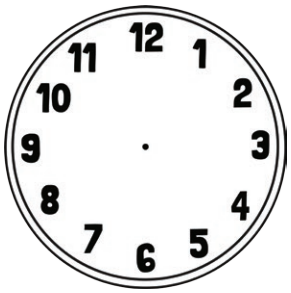

three quarters of an hour after 3:05

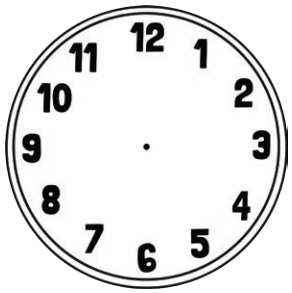

one hour and a half before 6:50

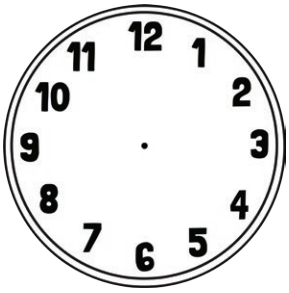

two and a half hours after 11:10

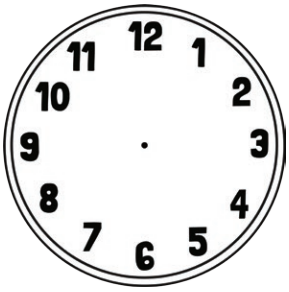

two hours, 40 minutes after 1:35

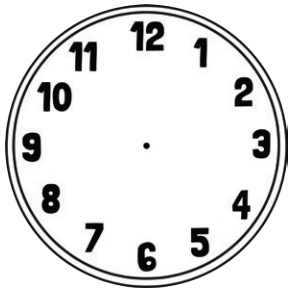

one hour fifty-five minutes before 3:25

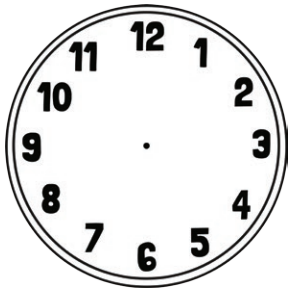

# Writing the Time **Answers**

Write the time...

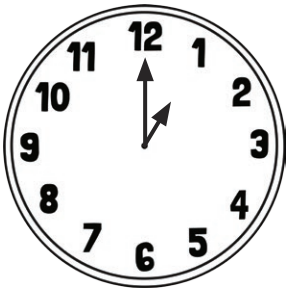

**1 hour before**

12 o'clock

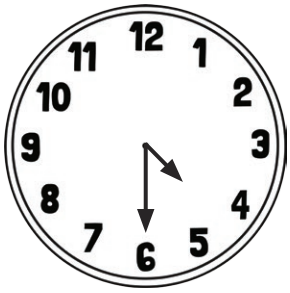

**1 hour after**

half past 5

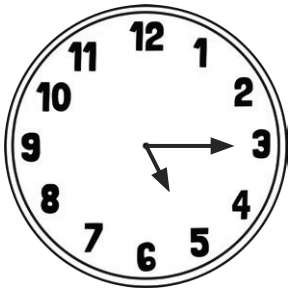

**3 hours before**

quarter past 2

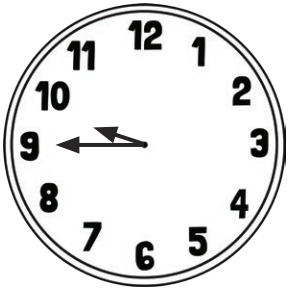

**4 hours after**

quarter to 2

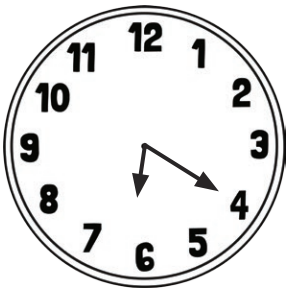

**20 minutes before**

6 o'clock

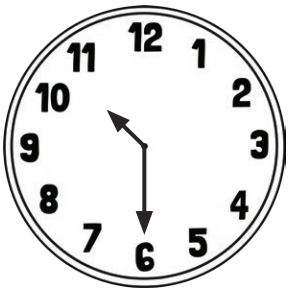

**40 minutes after**

11:10

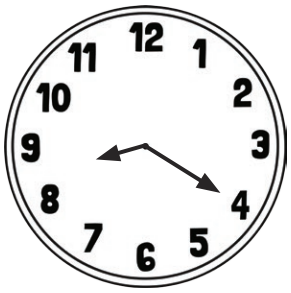

**half an hour before**

7:50

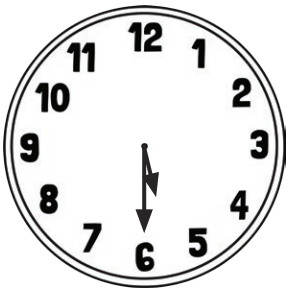

**three quarters of an hour after**

6:15

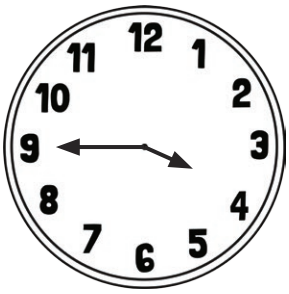

**one hour and a half before**

2:15

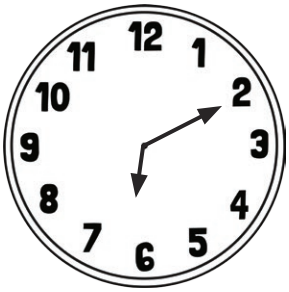

**two and a half hours after**

8:40

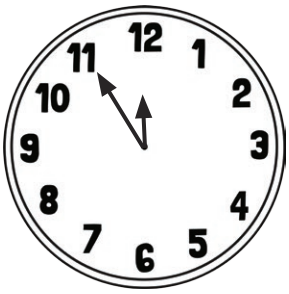

**two hours, 40 minutes after**

2:35

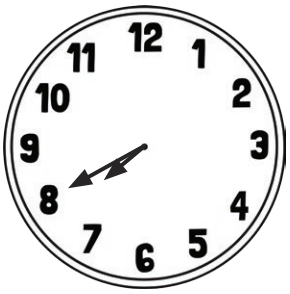

**one hour fifty-five minutes before**

5:45

# Drawing the Time **Answers**

Draw the time...

1 hour before 4 o'clock

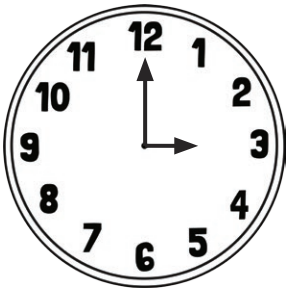

1 hour after half past 8

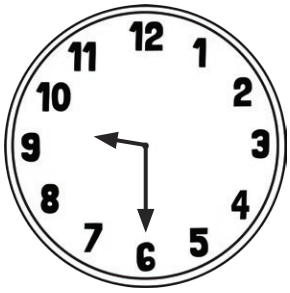

3 hours before quarter past 3

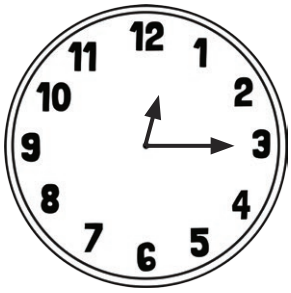

4 hours after quarter to 7

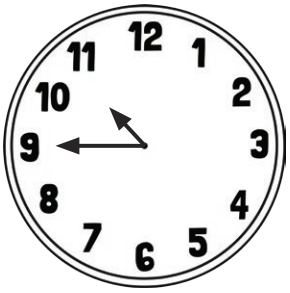

40 minutes before 5:40

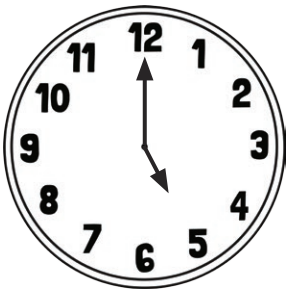

40 minutes after 2:05

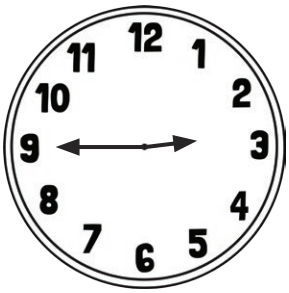

half an hour before 9:20

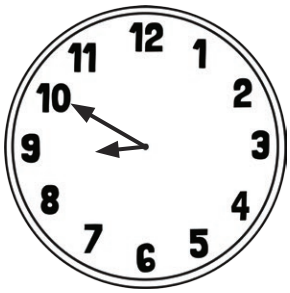

three quarters of an hour after 3:05

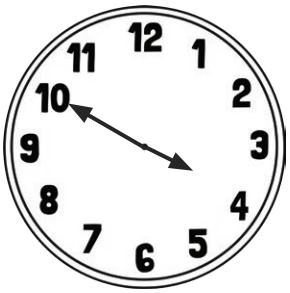

one hour and a half before 6:50

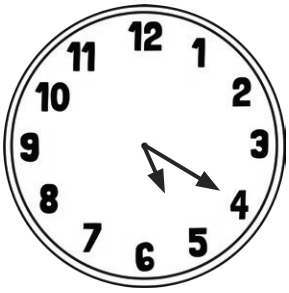

two and a half hours after 11:10

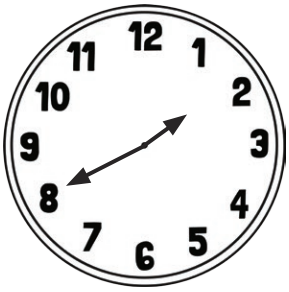

two hours, 40 minutes after 1:35

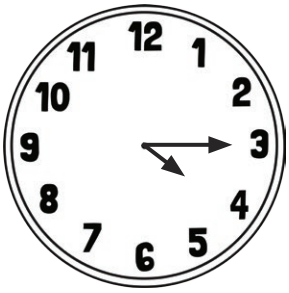

one hour fifty-five minutes before 3:25

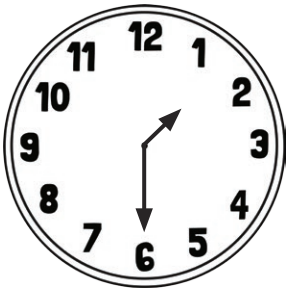

# Tell the Time in 24-Hour Format: Writing the Time Before and After

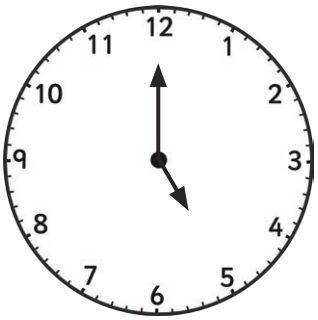

Tell the time on each clock, follow the instruction, and write in 24-hour format.
All the times are between noon and midnight.

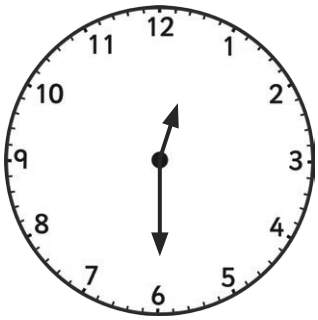

45 minutes before:

1 hour after:

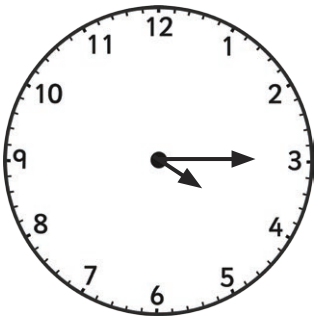

35 minutes before:

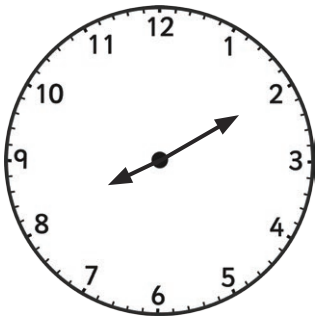

an hour and a half after

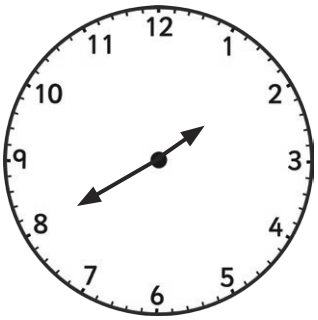

25 minutes before:

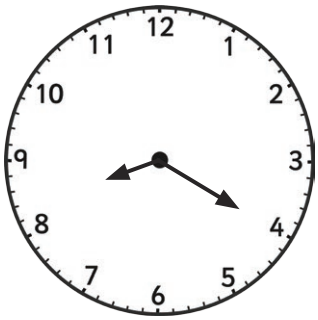

55 minutes after:

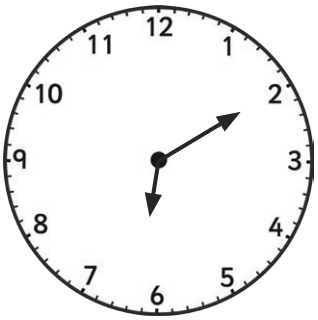

40 minutes before:

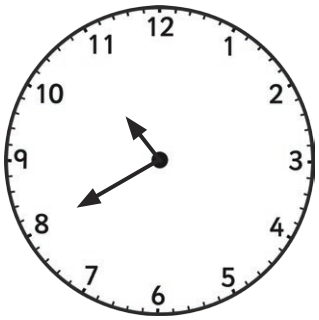

an hour and a quarter after:

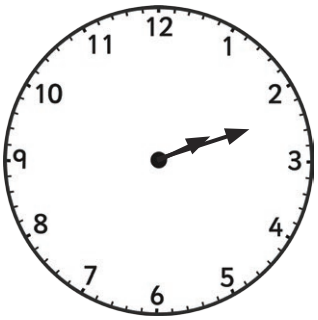

19 minutes before:

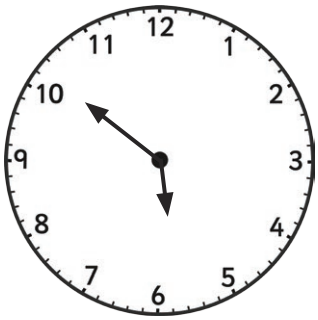

48 minutes after:

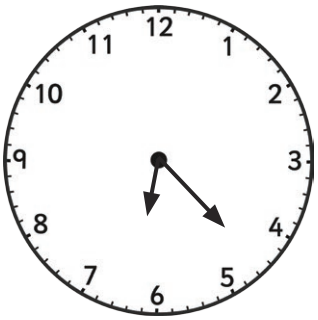

62 minutes before:

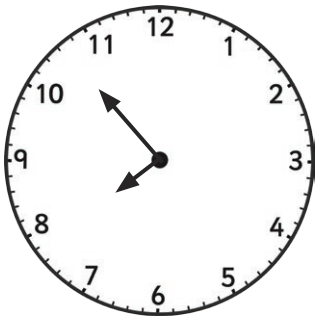

94 minutes after:

# Tell the Time in 24-Hour Format: Drawing the Time Before and After

Draw the time on each clock.

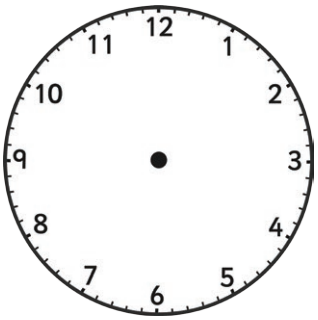

1 hour before
14:00

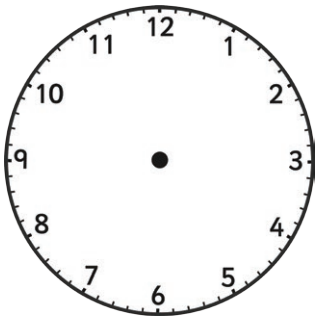

45 minutes after
15:15

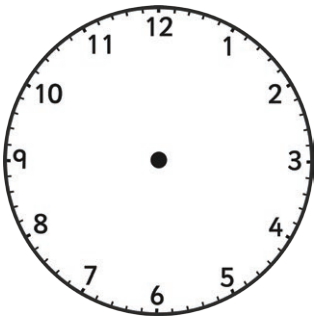

15 minutes before
20:10

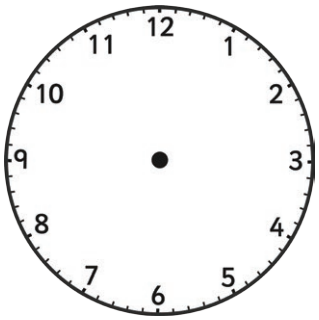

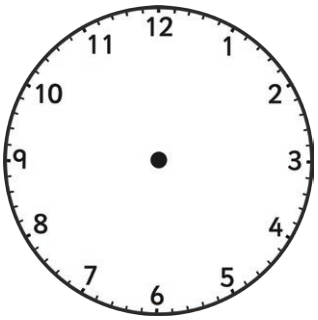

an hour and a quarter
after 19:50

25 minutes before
13:10

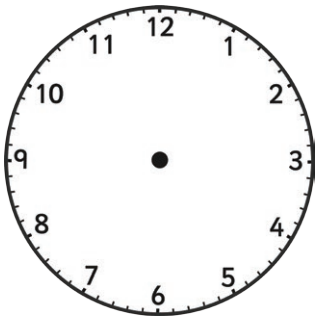

50 minutes after
22:35

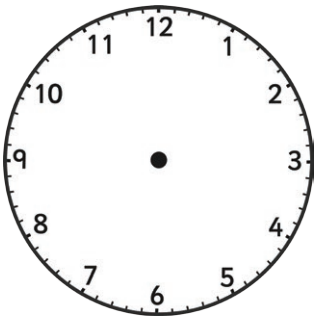

35 minutes before
16:50

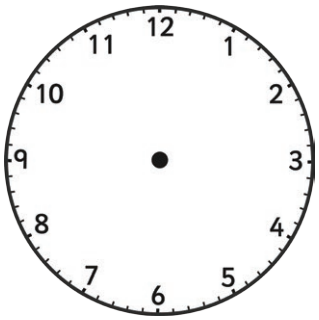

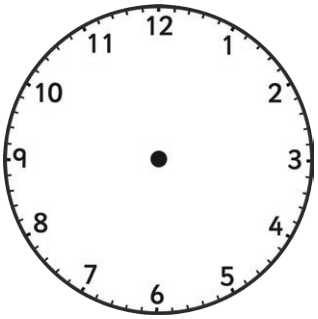

an hour and 50
minutes after 20:25

16 minutes before
12:56

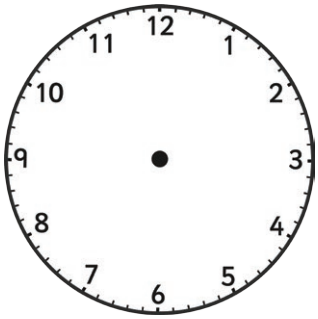

34 minutes after
19:52

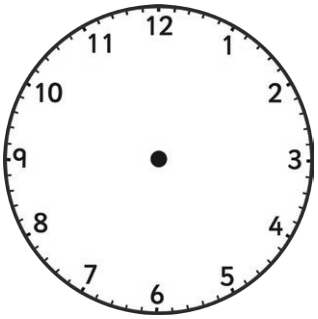

69 minutes before
16:23

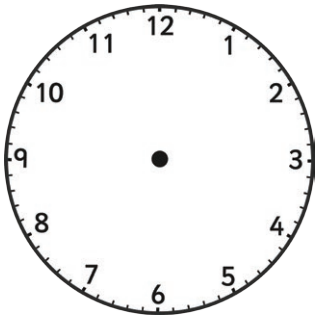

101 minutes after
18:54

# Tell the Time in 24-Hour Format:
## Writing the Time Before and After Answers

Tell the time on each clock, follow the instruction, and write in 24-hour format.
All the times are between noon and midnight.

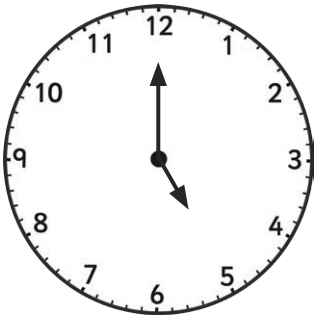

45 minutes before:

**16:15**

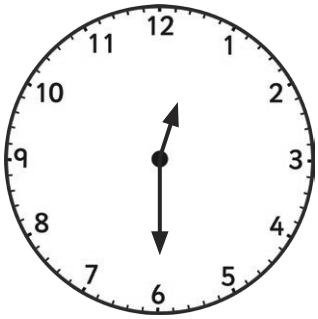

1 hour after:

**13:30**

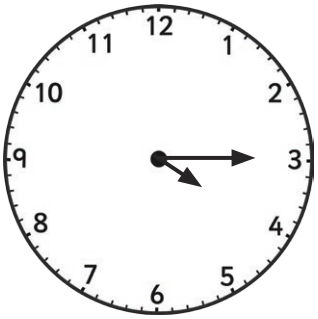

35 minutes before:

**15:40**

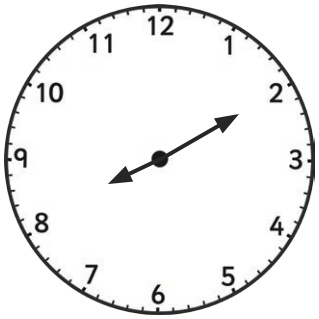

an hour and a half after:

**21:40**

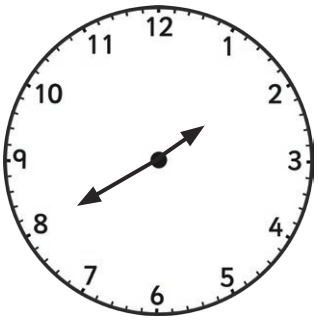

25 minutes before:

**13:15**

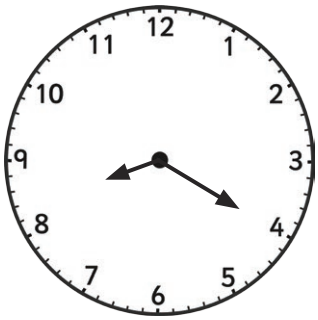

55 minutes after:

**21:15**

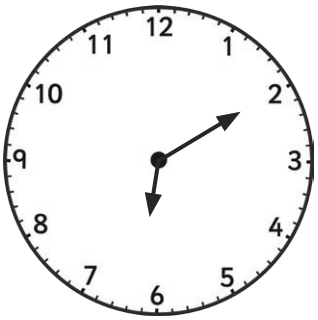

40 minutes before:

**17:30**

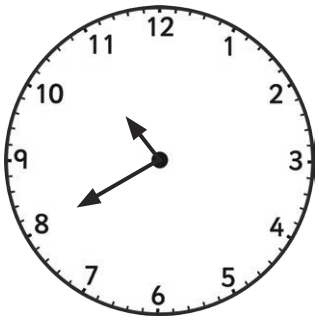

an hour and a quarter after:

**23:55**

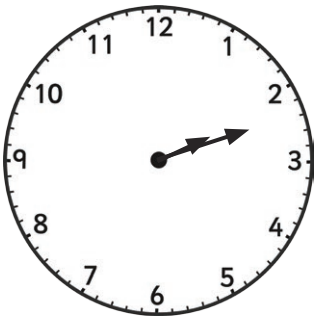

19 minutes before:

**13:53**

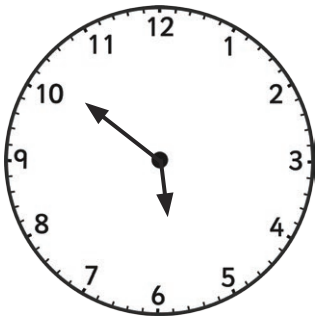

48 minutes after:

**18:39**

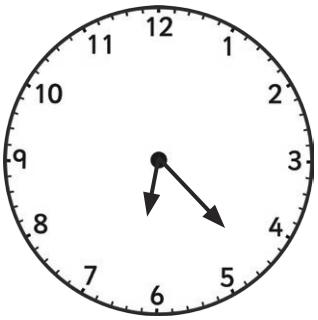

62 minutes before:

**17:21**

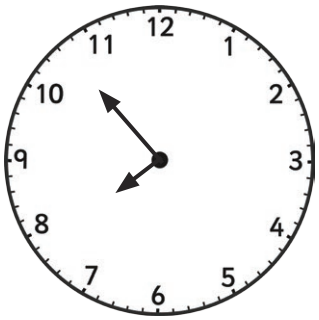

94 minutes after:

**21:27**

# Tell the Time in 24-Hour Format:
## Drawing the Time Before and After Answers

Draw the time on each clock.

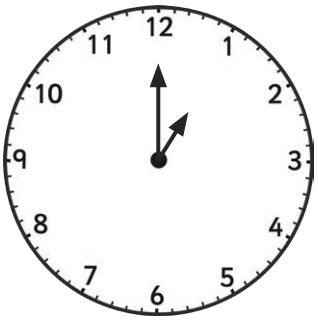

1 hour before
14:00

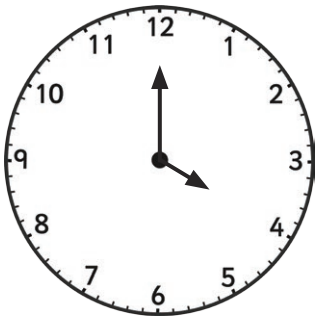

45 minutes after
15:15

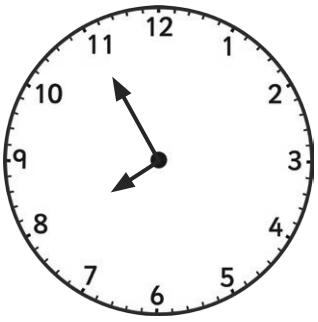

15 minutes before
20:10

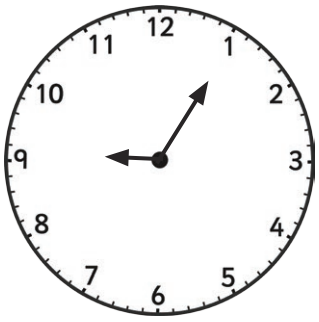

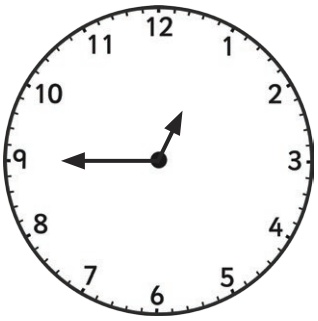

an hour and a quarter
after 19:50

25 minutes before
13:10

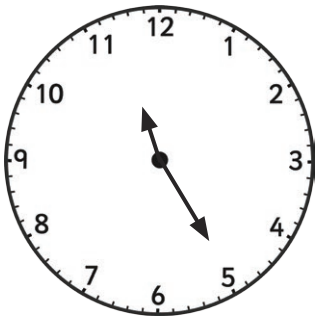

50 minutes after
22:35

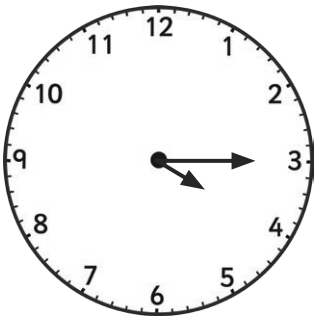

35 minutes before
16:50

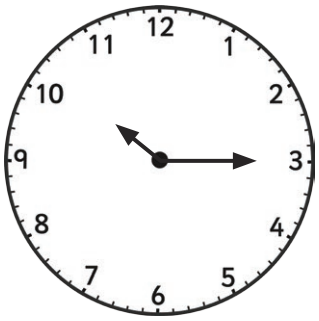

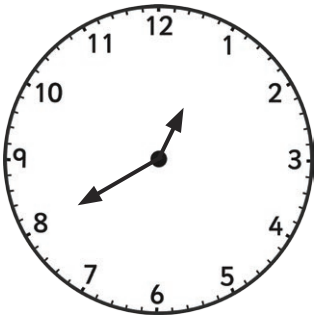

an hour and 50
minutes after 20:25

16 minutes before
12:56

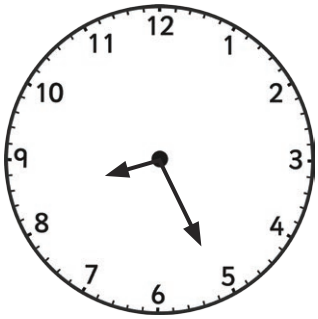

34 minutes after
19:52

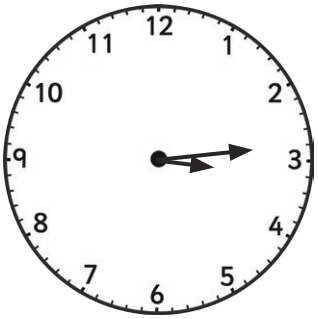

69 minutes before
16:23

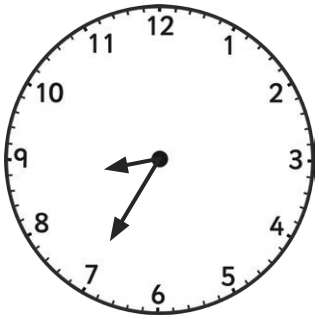

101 minutes after
18:54

# Read, Write and Compare the Time: Before and After

Read the clock and work out the time before or after. Write your answer in 24-hour format.

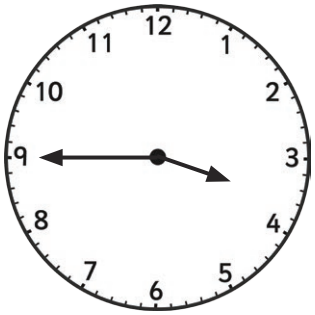

Twenty minutes after

_____

_____

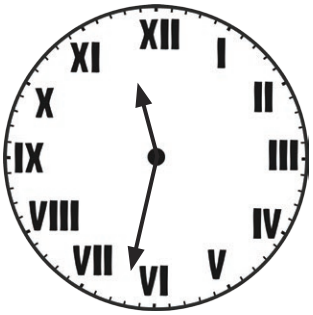

One hour and fifty minutes before

_____

_____

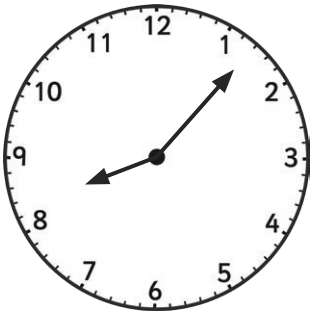

3 hours and 27 minutes after

_____

_____

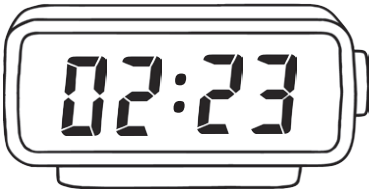


Ninety minutes before

_____

_____

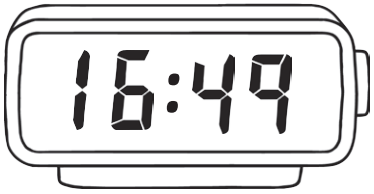


One hour and forty-two minutes after

_____

_____

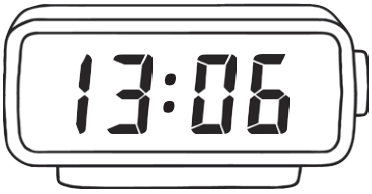


93 minutes before

_____

_____

Draw or write the time on the clock.

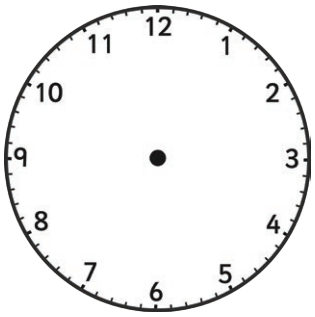

Twenty minutes after 14:52

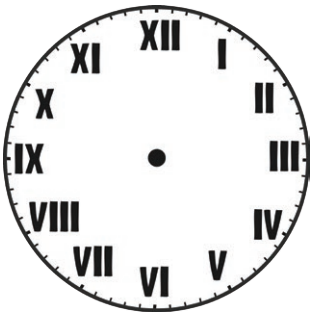

One hour and twenty minutes before 5:19 a.m.

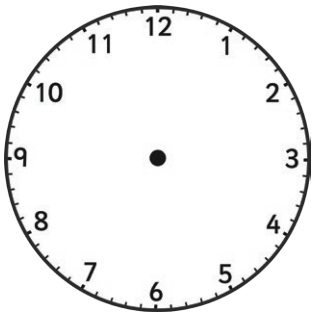

5 hours and 40 minutes after 19:44

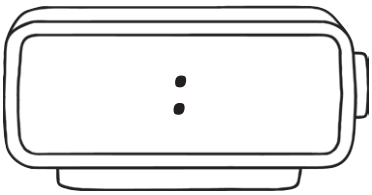

Eighty minutes before 10:15 a.m.

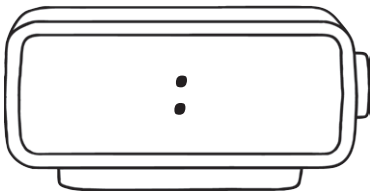

Two hours and forty-six minutes before 20:04

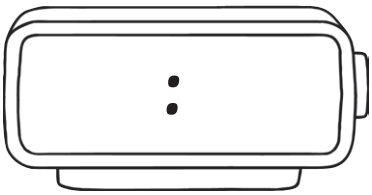

104 minutes after 22:42

# Read, Write and Compare the Time: What's the Difference?

All clocks show the time on the same day unless indicated.

Write the difference between each pair of clocks in:

a) hours and minutes

b) minutes alone

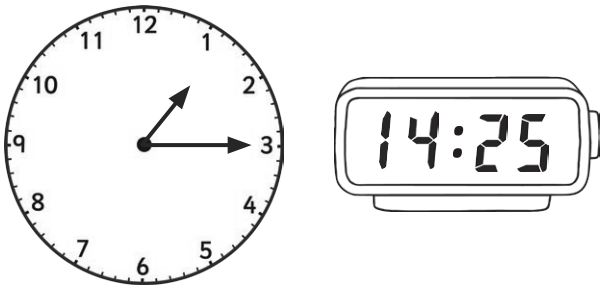

Afternoon

a) _____

b) _____

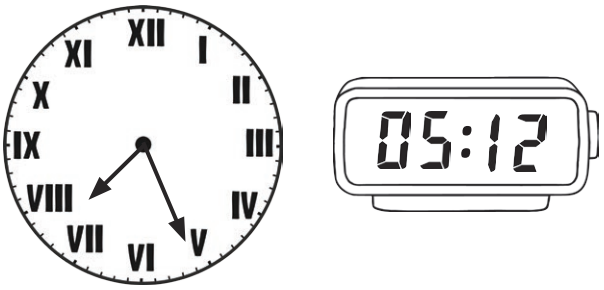

Morning

a) _____

b) _____

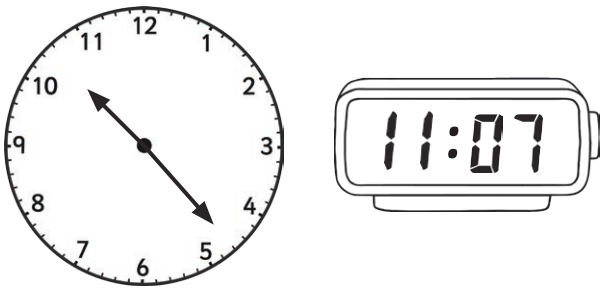

Morning

a) _____

b) _____

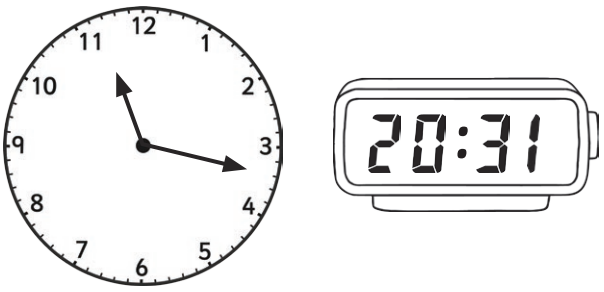

Evening

a) _____

b) _____

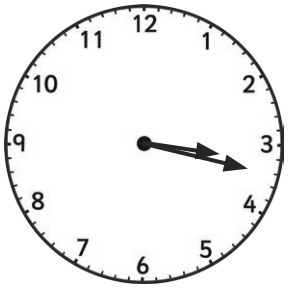

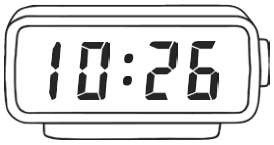


Afternoon

a) _____

b) _____

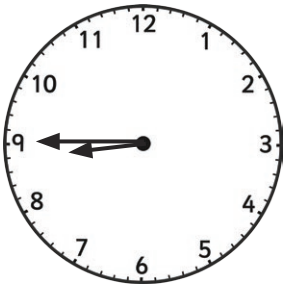

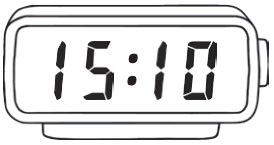


Morning

a) _____

b) _____

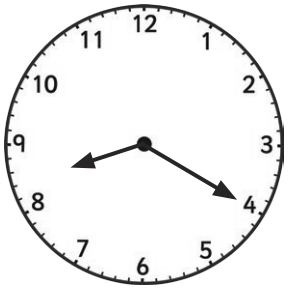

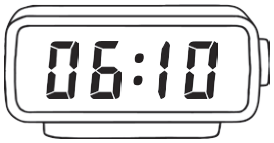


The next day

Evening

a) _____

b) _____

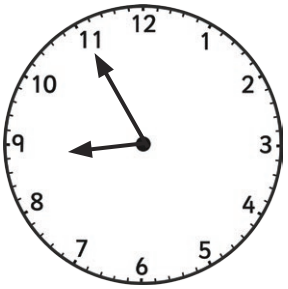

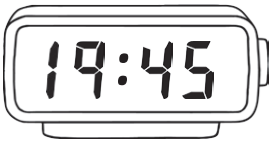


The previous day

Morning

a) _____

b) _____

# Read, Write and Compare the Time: Before and After Answers

Read the clock and work out the time before or after. Write your answer in 24-hour format.

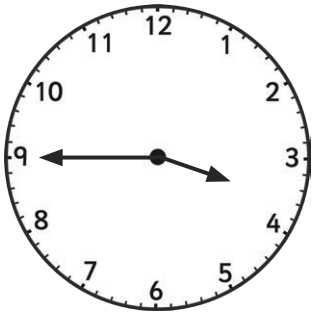

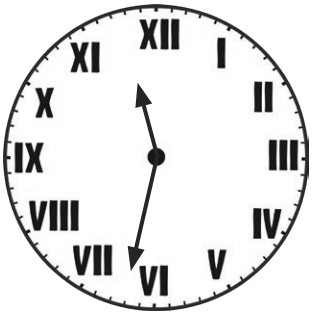

Twenty minutes after

**04:05 or 16:05**

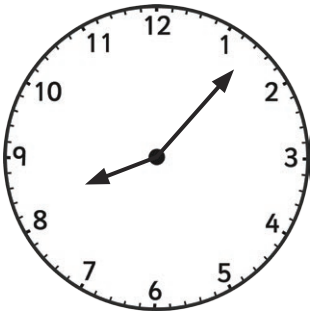

One hour and fifty minutes before

**09:42 or 21:42**

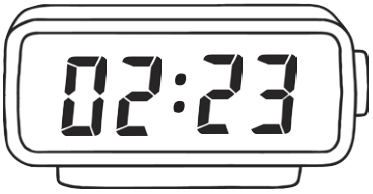

3 hours and 27 minutes after

**11:34 or 23:34**

Ninety minutes before

**00:53**

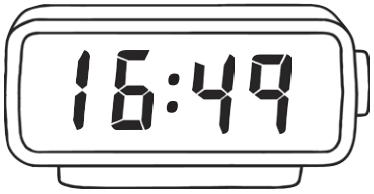


One hour and forty-two minutes after

**18:31**

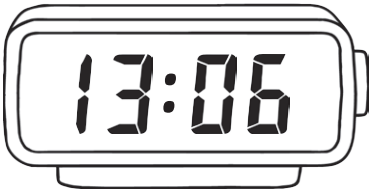


93 minutes before

**11:33**

# Read, Write and Compare the Time: Before and After Answers

Draw or write the time on the clock.

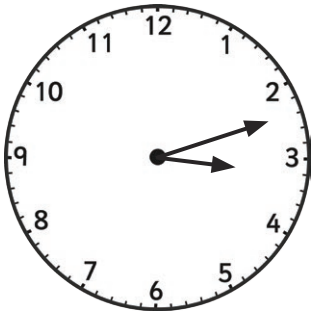

Twenty minutes after 14:52

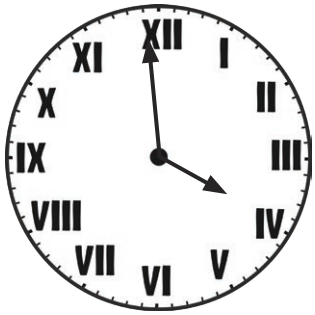

One hour and twenty minutes before 5:19 a.m.

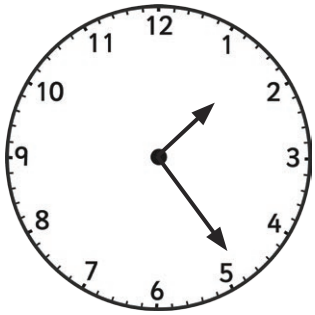

5 hours and 40 minutes after 19:44

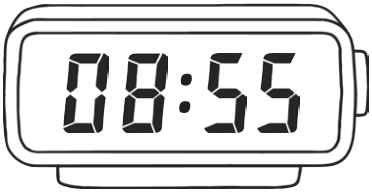


Eighty minutes before 10:15 a.m.

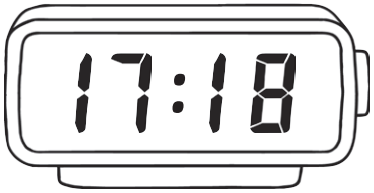


Two hours and forty-six minutes before 20:04

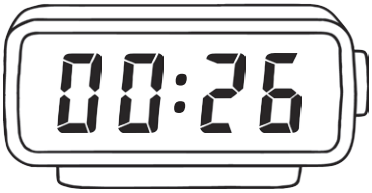


104 minutes after 22:42

# Read, Write and Compare the Time: What's the Difference? Answers

All clocks show the time on the same day unless indicated.

Write the difference between each pair of clocks in:

a) hours and minutes

b) minutes alone

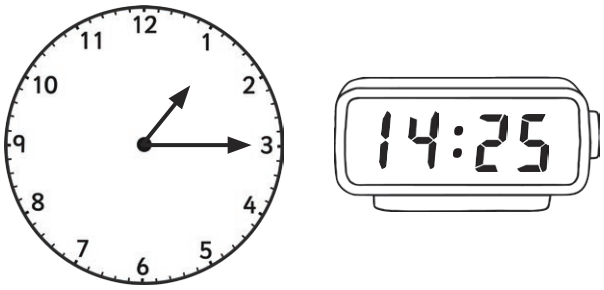

Afternoon

a) **1 hour 10 minutes**

b) **70 minutes**

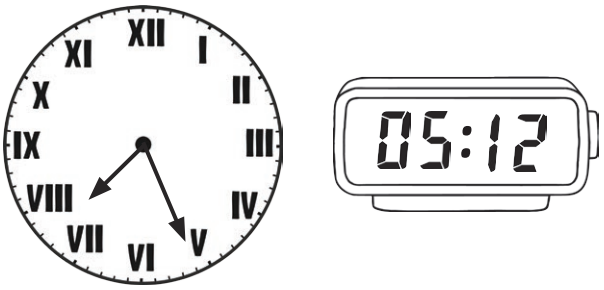

Morning

a) **2 hours 14 minutes**

b) **134 minutes**

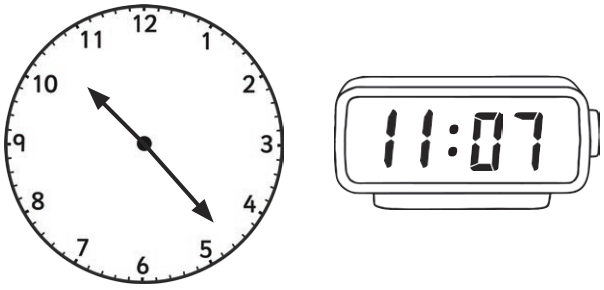

Morning

a) **44 minutes**

b) **44 minutes**

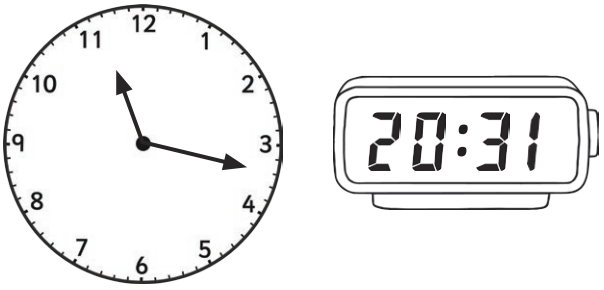

Evening

a) **2 hours 46 minutes**

b) **166 minutes**

# Read, Write and Compare the Time: What's the Difference? Answers

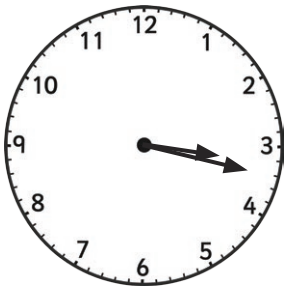

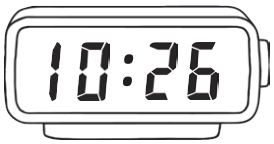


Afternoon

a) **4 hours 51 minutes**

b) **291 minutes**

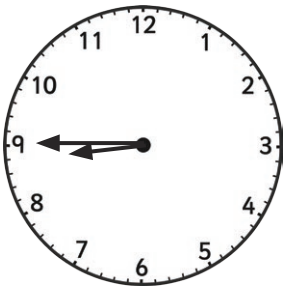

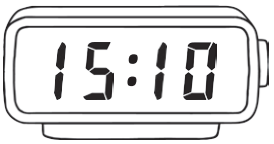


Morning

a) **6 hours 25 minutes**

b) **385 minutes**

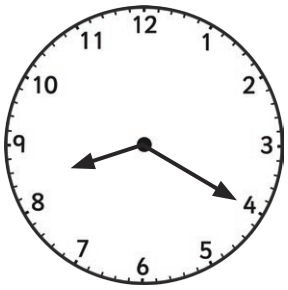

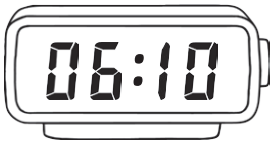


The next day

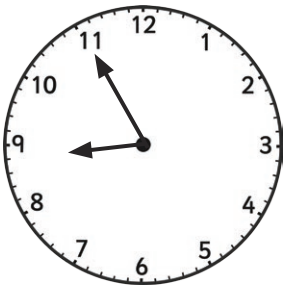

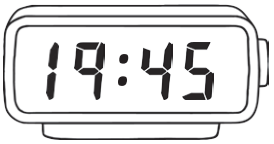

Evening

a) **9 hours 50 minutes**

b) **590 minutes**

The previous day

Morning

a) **13 hours 10 minutes**

b) **790 minutes**

# Tell the Time: Writing the Time

Write the time that is **1 hour before** the time on each clock.

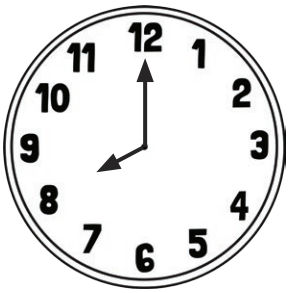

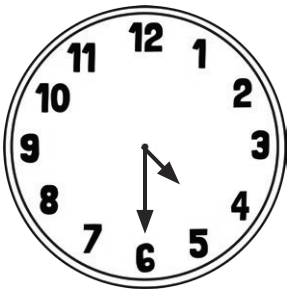

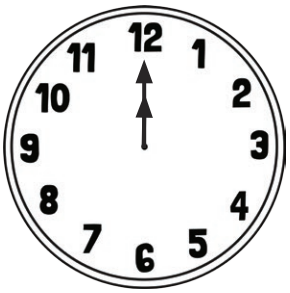

Write the time that is **1 hour after** the time on each clock.

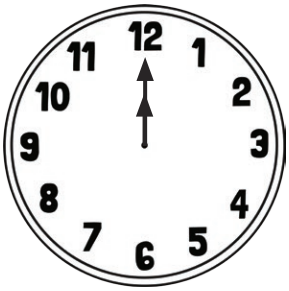

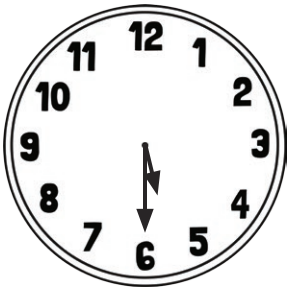

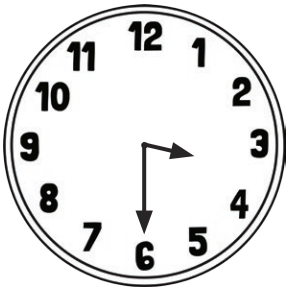

Write the time that is **2 hours before** the time on each clock.

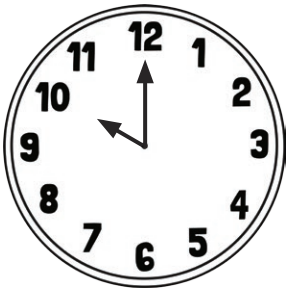

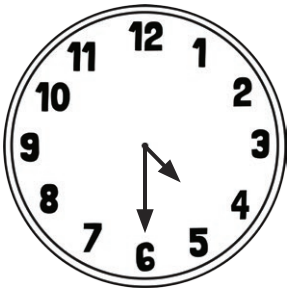

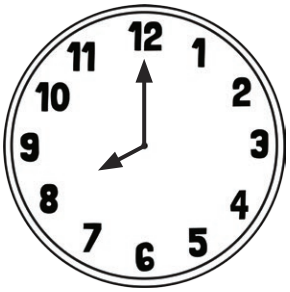

Write the time that is **2 hours after** the time on each clock.

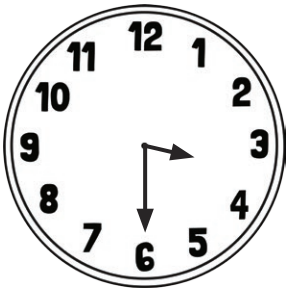

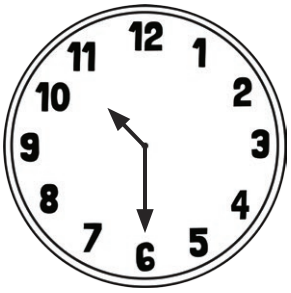

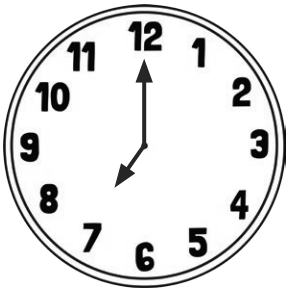

# Tell the Time: Drawing the Time

Draw the time on each clock that is **1 hour before** the given time.

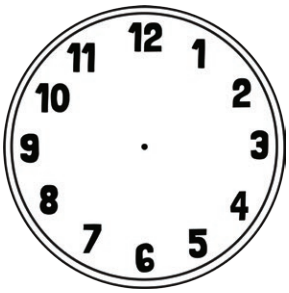

4 o'clock

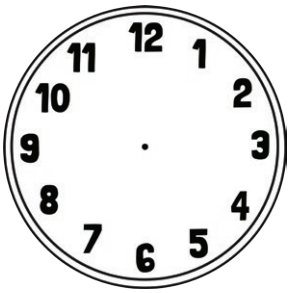

half past 1

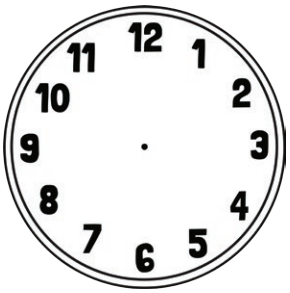

10 o'clock

Draw the time on each clock that is **1 hour after** the given time.

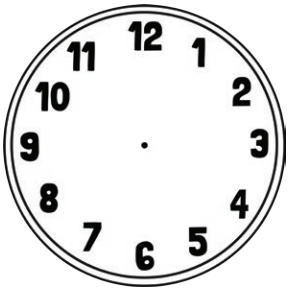

9 o'clock

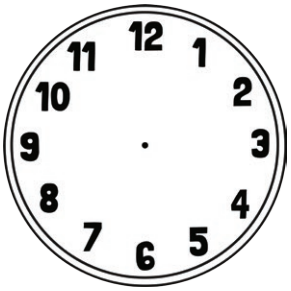

half past 2

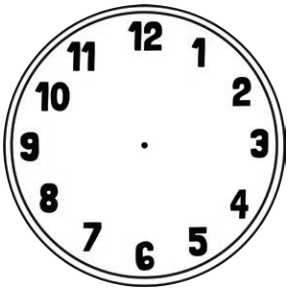

half past 11

Draw the time on each clock that is **2 hours before** the given time.

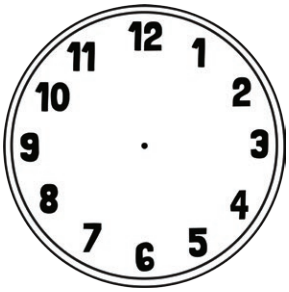

3 o'clock

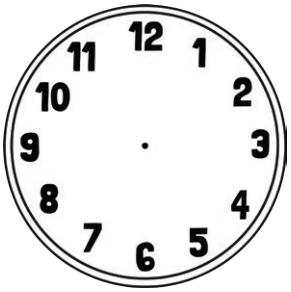

half past 12

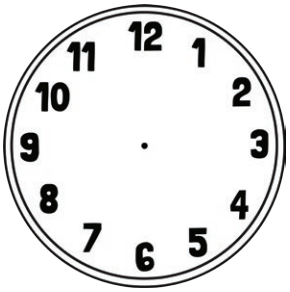

6 o'clock

Draw the time on each clock that is **2 hours after** the given time.

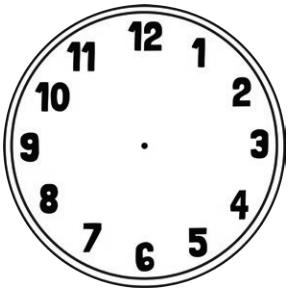

half past 7

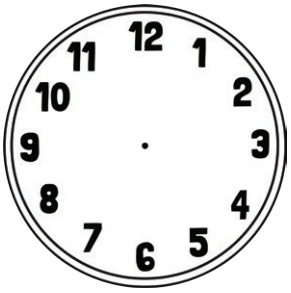

half past 5

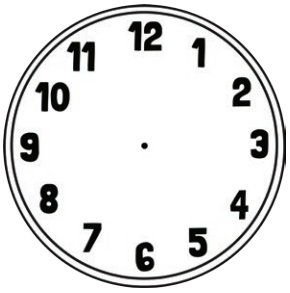

8 o'clock

# Writing the Time **Answers**

Write the time that is **1 hour before** the time on each clock.

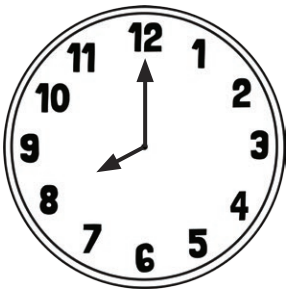

7 o'clock

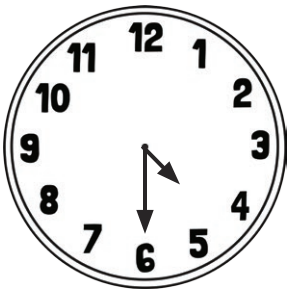

half past 3

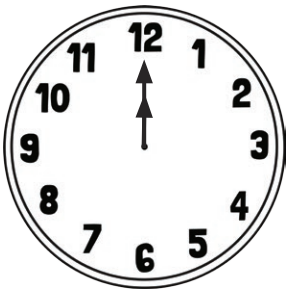

11 o'clock

Write the time that is **1 hour after** the time on each clock.

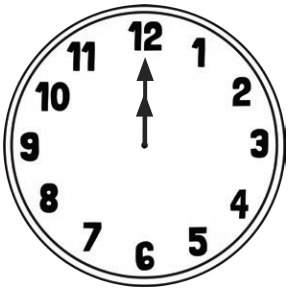

1 o'clock

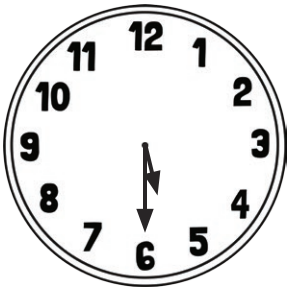

half past 6

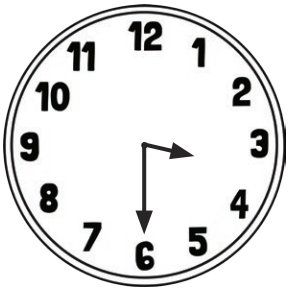

half past 4

Write the time that is **2 hours before** the time on each clock.

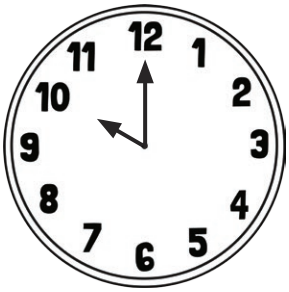

8 o'clock

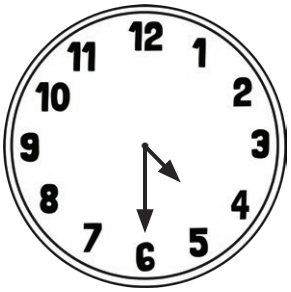

half past 2

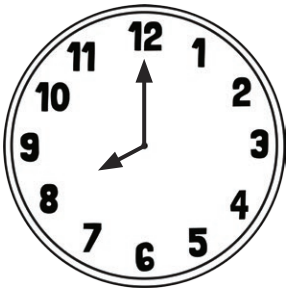

6 o'clock

Write the time that is **2 hours after** the time on each clock.

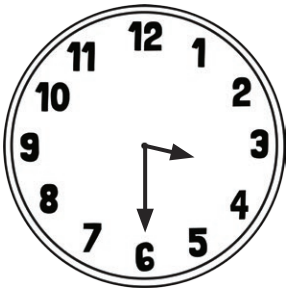

half past 5

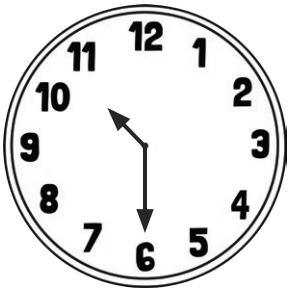

half past 12

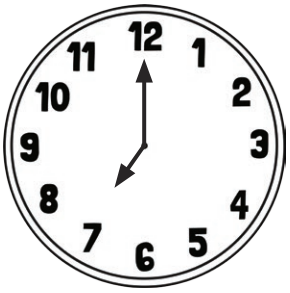

9 o'clock

# Drawing the Time **Answers**

Draw the time on each clock that is **1 hour before** the given time.

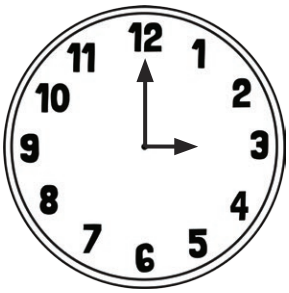

4 o'clock

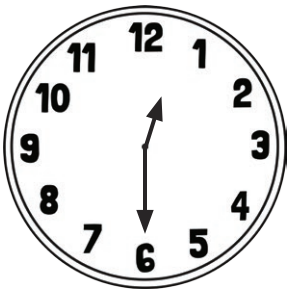

half past 1

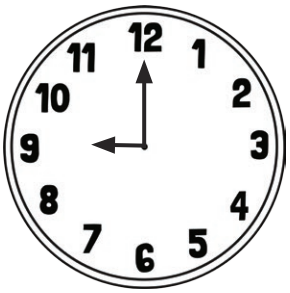

10 o'clock

Draw the time on each clock that is **1 hour after** the given time.

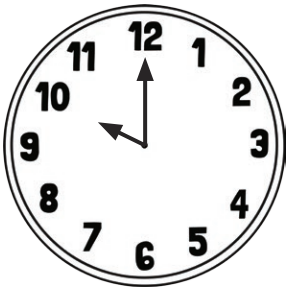

9 o'clock

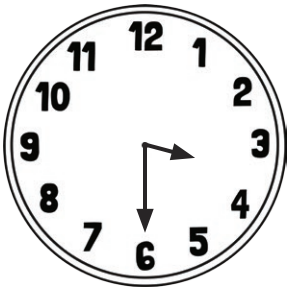

half past 2

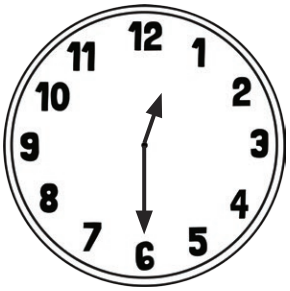

half past 11

Draw the time on each clock that is **2 hours before** the given time.

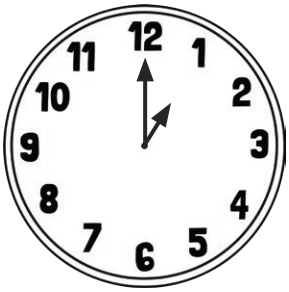

3 o'clock

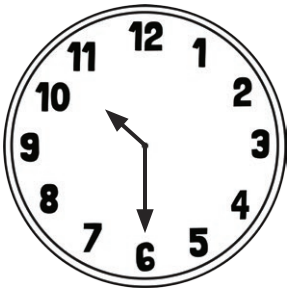

half past 12

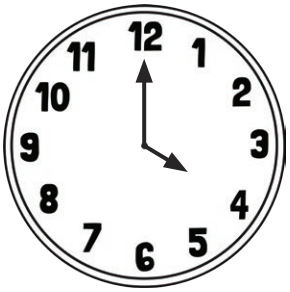

6 o'clock

Draw the time on each clock that is **2 hours after** the given time.

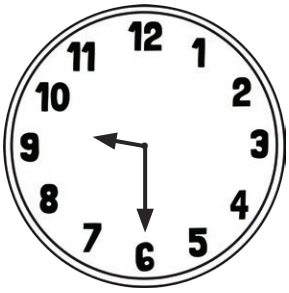

half past 7

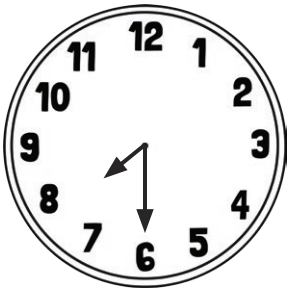

half past 5

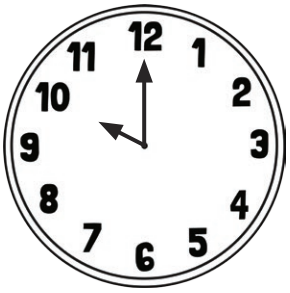

8 o'clock