Multiplication and Division

Answers

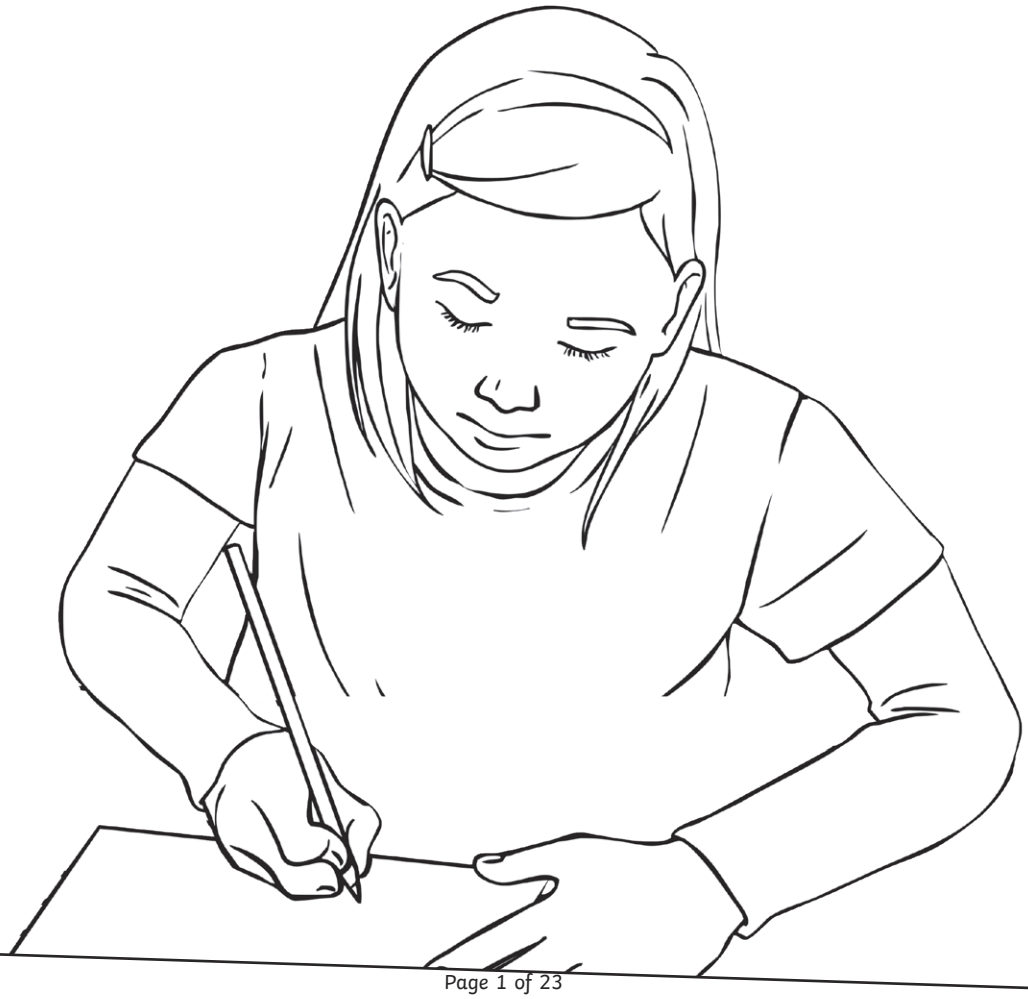

Year 3 Maths

Word Search
4 Times Table

Answer the calculations below and find the answers in the word search:

4 x 3 = 12
4 x 4 = 16
4 x 11 = 44
4 x 8 = 32
4 x 10 = 40
4 x 2 =8

f	t	h	i	r	t	y	t	w	o
t	o	h	f	o	r	t	y	w	o
w	t	r	s	i	x	e	e	t	e
e	w	r	t	e	s	e	s	h	i
l	s	e	l	y	n	l	h	i	g
v	k	i	e	t	f	e	e	r	h
e	a	e	y	e	a	o	t	t	t
f	o	r	t	e	o	o	u	y	e
o	n	n	e	e	t	h	g	r	e
s	i	x	t	e	e	n	b	n	n

visit twinkl.com

Word Search
3 Times Table

Answer the calculations below and find the answers in the word search:

3 x 3 = 9
3 x 4 = 12
3 x 10 = 30
3 x 6 = 18
3 x 2 = 6
3 x 7 =21

e	t	h	i	r	t	y	n	e	l
t	n	h	x	t	t	e	r	t	o
w	i	u	e	d	b	i	w	n	e
e	n	r	w	e	s	e	e	o	s
l	e	e	l	p	n	e	h	u	i
v	k	e	e	t	t	i	e	r	x
e	a	e	y	h	a	u	t	n	e
m	q	o	g	e	o	o	k	i	e
o	n	i	e	e	t	h	g	n	e
e	e	d	j	p	z	o	b	n	n

visit twinkl.com

Word Search
8 Times Table

Answer the calculations below and find the answers in the word search:

5 x 8 = 40
8 x 7 = 56
8 x 3 = 24
4 x 8 = 32
8 x 10 = 20
8 x 2 = 16

t	o	e	v	e	n	e	y	i	e
h	w	h	t	w	e	i	v	e	f
i	t	e	e	d	b	g	n	o	i
r	y	e	n	e	s	h	r	h	f
t	t	e	e	t	y	t	e	i	t
y	r	i	r	t	y	y	e	r	y
t	i	y	t	r	o	f	t	t	s
w	h	e	w	u	o	u	o	y	i
o	t	o	o	e	t	e	o	u	x
e	s	i	x	t	e	e	n	n	r

visit twinkl.com

Division by 3 Race

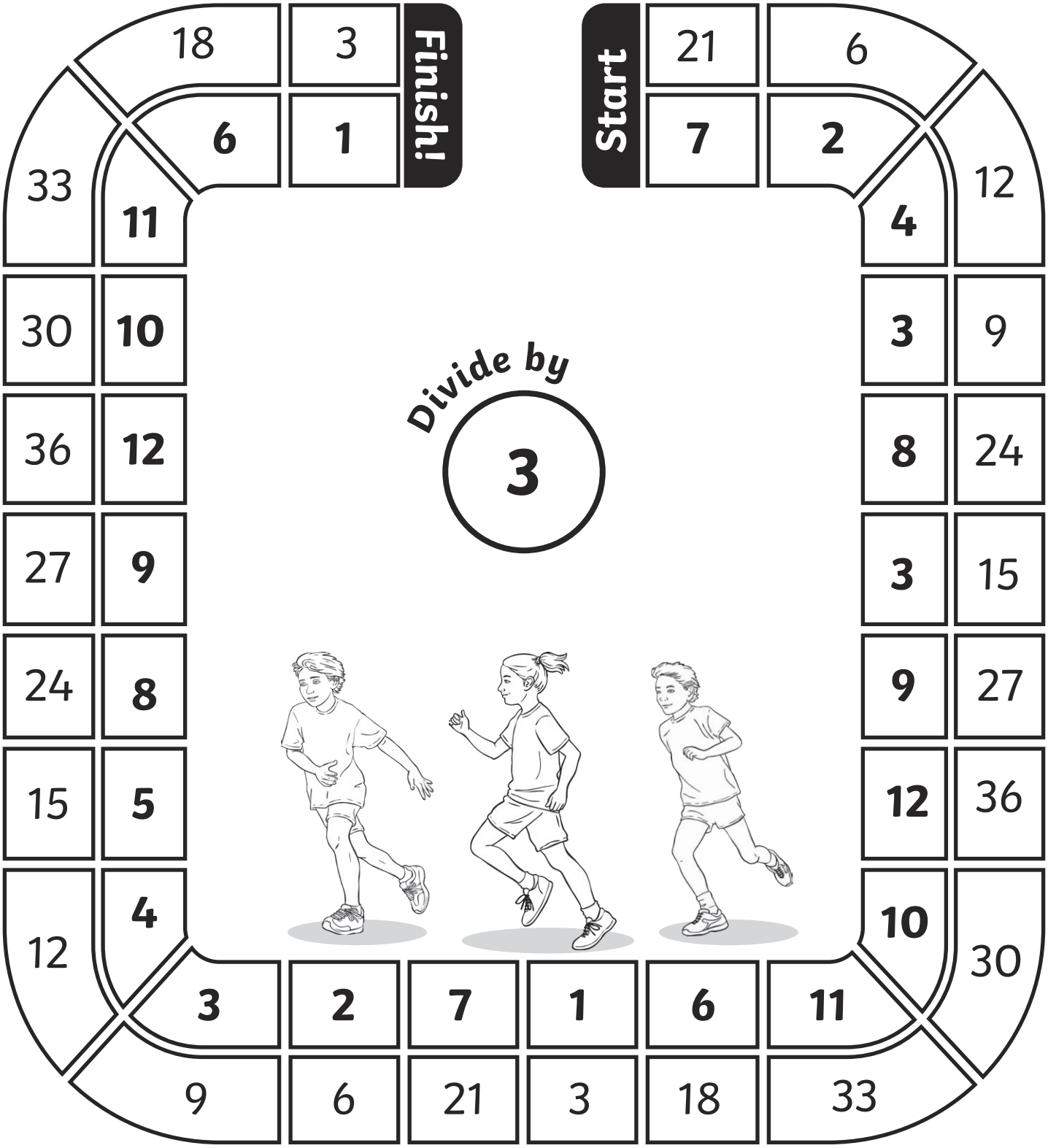

Take the number in the circle below and divide the numbers outside of the track by it. Write your answers as you go and see how long it takes you to finish the race!

visit twinkl.com

Division by 4 Race

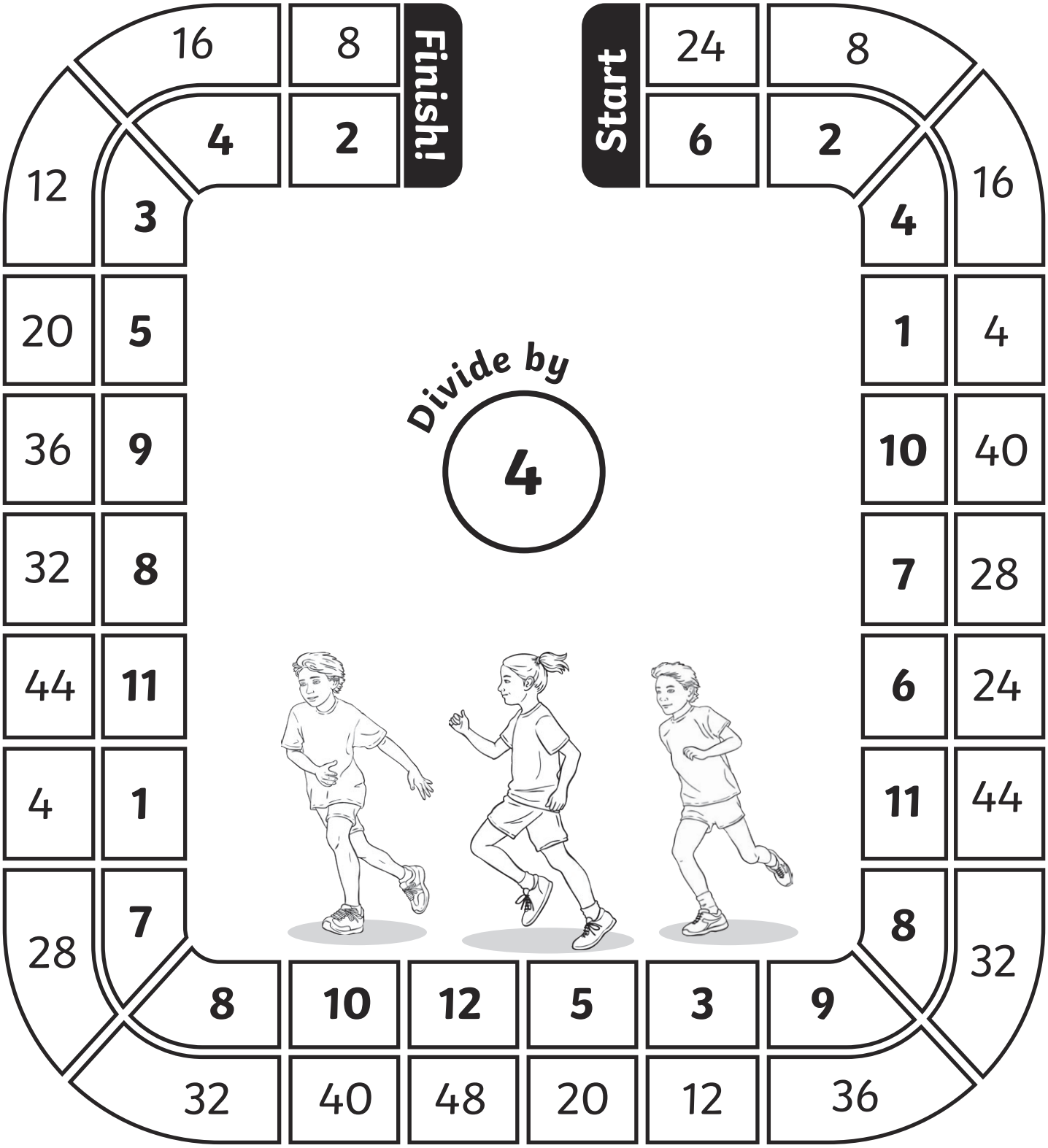

Take the number in the circle below and divide the numbers outside of the track by it. Write your answers as you go and see how long it takes you to finish the race!

visit twinkl.com

Division by 8 Race

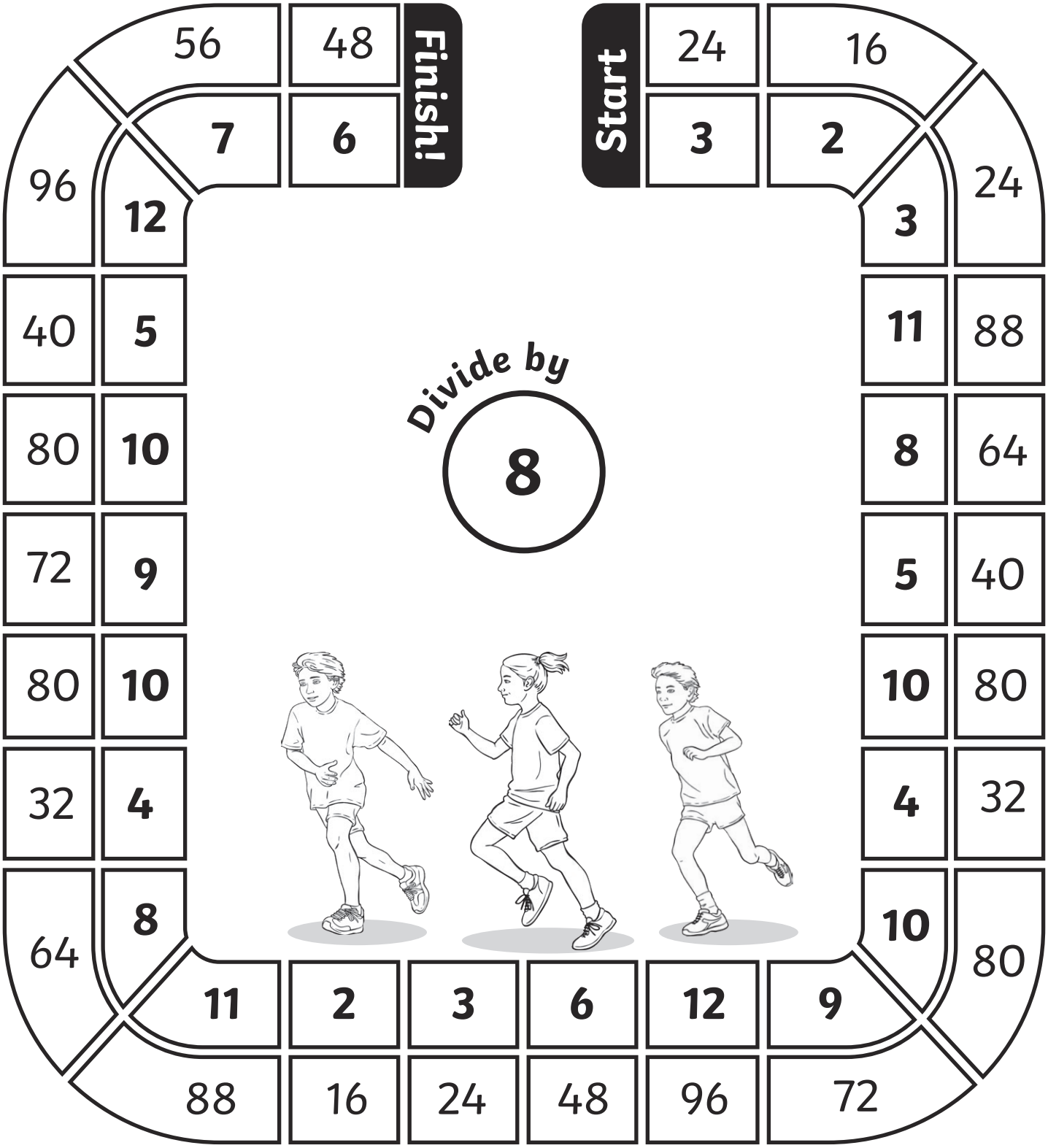

Take the number in the circle below and divide the numbers outside of the track by it. Write your answers as you go and see how long it takes you to finish the race!

visit twinkl.com

Table at the Double

Find the 2x table by doubling each number. Find the 4x table by doubling the 2x table. Find the 8 times table by doubling the 4x table. Can you complete the whole sheet?

Number	x2	x4	x8
2	4	8	16
3	6	12	24
4	8	16	32
5	10	20	40
6	12	24	48
7	14	28	56
8	16	32	64
9	18	36	72
10	20	40	80
11	22	44	88
12	24	48	96
15	30	60	120
20	40	80	160
50	100	200	400
100	200	400	800

visit twinkl.com

Multiplication Triangles Sheet 1

Fill in the blanks in these multiplication triangles.

1. 80 ÷ ÷ 8 x [10]
2. [32] ÷ ÷ 4 x 8
3. 12 ÷ ÷ [4] x 3
4. 6 ÷ ÷ 3 x [2]
5. [16] ÷ ÷ 8 x 2
6. 3 ÷ ÷ [3] x 1
7. 20 ÷ ÷ 4 x [5]
8. [16] ÷ ÷ 4 x 4
9. 24 ÷ ÷ [8] x 3
10. 96 ÷ ÷ 8 x [12]
11. [28] ÷ ÷ 4 x 7
12. 88 ÷ ÷ [8] x 11

visit twinkl.com

Multiplication Triangles Sheet 2

Fill in the blanks in these multiplication triangles.

13
24
÷ ÷
8 x [3]

14
[36]
÷ ÷
4 x 9

15
15
÷ ÷
[3] x 5

16
21
÷ ÷
3 x [7]

17
[72]
÷ ÷
8 x 9

18
40
÷ ÷
[8] x 5

19
20
÷ ÷
4 x [5]

20
[24]
÷ ÷
4 x 6

21
36
÷ ÷
[3] x 12

22
12
÷ ÷
3 x [4]

23
[64]
÷ ÷
8 x 8

24
56
÷ ÷
[8] x 7

visit twinkl.com

Mental Multiplication

Try using these mental calculation strategies to see how many of these calculations you can perform mentally.

x4

Double the number and then double it again.

e.g. 13 x 4 = 52
(13 x 2 = 26,
26 x 2 = 52)

x5

Double the number by 10 an then half it.

e.g. 14 x 5 = 70
(14 x 10 = 140,
140 ÷ 2 = 70)

x8

Double the number, double it again and then double it a third time.

e.g. 13 x 8 = 104
(13 x 2 = 26, 26 x 2 = 52,
52 x 2 = 104)

x9

Multiply the number by 10 and then subtract the number.

e.g. 15 x 9 = 135
(15 x 10 = 150,
150 - 15 = 135)

x11

Multiply the number by 10 and then add the number.

e.g. 7 x 11 = 77
(7 x 10 = 70,
7 + 7 =77)

x15

Multiply the number by 10 and thena add half of the total.

e.g. 12 x 15 = 180
(12 x 10 = 120,
120 ÷ 2 = 60, 60 + 120 = 180)

1. 14 x 4 = **56**
2. 13 x 5 = **65**
3. 6 x 8 = **48**
4. 8 x 9 = **72**
5. 9 x 11 = **99**
6. 6 x 15 = **90**
7. 15 x 4 = **60**
8. 9 x 5 = **45**
9. 12 x 8 = **96**
10. 13 x 9 = **117**
11. 10 x 11 = **110**
12. 12 x 15 = **45**
13. 15 x 4 = **60**
14. 20 x 5 =**100**
15. 5 x 8 =**40**
16. 12 x 9 = **108**
17. 13 x 11 = **143**
18. 8 x 15 = **120**
19. 4 x 8 = **32**
20. 9 x 15 = **135**
21. 11 x 15 = **165**
22. 14 x 8 = **112**

visit twinkl.com

Multiplying 2-digit Numbers by 1-digit Numbers Using the Grid Method

1

x	10	3
9	90	27

2

x	70	1
5	350	5

3

x	50	6
5	250	30

4

x	20	3
3	60	9

5

x	80	9
9	720	81

6

x	60	3
7	420	21

7

x	70	5
7	490	35

8

x	10	3
5	50	15

9

x	20	8
9	180	72

10

x	50	3
8	400	24

visit twinkl.com

New Bus Stop Method Formal Division of 2-digit Numbers

LO: I can use a formal method of division.

1. 69 ÷ 3 = **23**
2. 88 ÷ **4 = 22**
3. **90 ÷ 5 = 18**
4. **76 ÷ 4 = 19**
5. **72 ÷ 3 = 24**
6. **70 ÷ 5 = 14**
7. **24 ÷ 2 = 12**
8. **56 ÷ 4 = 14**
9. **36 ÷ 3 = 12**
10. **65 ÷ 5 = 13**
11. **96 ÷ 4 = 24**
12. **90 ÷ 6 = 15**
13. **96 ÷ 8 = 12**
14. **96 ÷ 6 =16**
15. **88 ÷ 8 = 11**
16. **80 ÷ 4 = 20**
17. **95 ÷ 5 = 19**
18. **92 ÷ 4 = 23**
19. **46 ÷ 2 = 23**
20. **78 ÷ 6 = 13**
21. **92 ÷ 4 = 23**
22. **84 ÷ 4 = 21**
23. **72 ÷ 3 = 24**
24. **70 ÷ 7 = 10**
25. **88 ÷ 4 = 22**
26. **80 ÷ 5 = 16**
27. **98 ÷ 7 = 14**
28. **66 ÷ 3 = 22**
29. **84 ÷ 4 = 21**
30. **91 ÷ 7 = 13**

visit twinkl.com

Division using a Numberline

1. 8 ÷ 2 = 4
2. 9 ÷ 3 = 3
3. 12 ÷ 4 = 3
4. 12 ÷ 3 = 4
5. 18 ÷ 3 = 6
6. 18 ÷ 6 = 3
7. 36 ÷ 3 = 12
8. 48 ÷ 4 = 12
9. 18 ÷ 3 = 6
10. 18 ÷ 6 = 3
11. 28 ÷ 7 = 4
12. 32 ÷ 8 = 4
13. 42 ÷ 3 = 14
14. 32 ÷ 4 = 8
15. 52 ÷ 4 = 13
16. 70 ÷ 5 = 14
17. 48 ÷ 6 = 8
18. 54 ÷ 6 = 9
19. 96 ÷ 8 = 12
20. 88 ÷ 8 = 11
21. 88 ÷ 4 = 22
22. 64 ÷ 8 = 8
23. 91 ÷ 7 = 13
24. 108 ÷ 9 = 12

visit twinkl.com

I'm Thinking of a Number

Use the inverse operation to work backwards and find the original number.

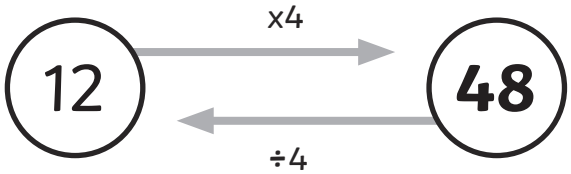

Example:

Samiya is thinking of a number. She multiplies it by 4 and her new number is 48. What number was she first thinking of?

Questions:

1.

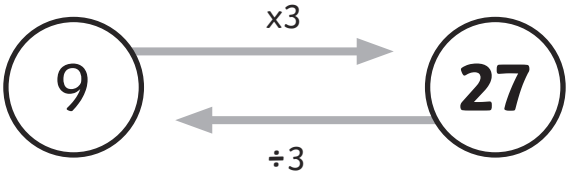

Nat is thinking of a number. He multiplies it by 3 and his new number is 27. What number was he first thinking of?

2.

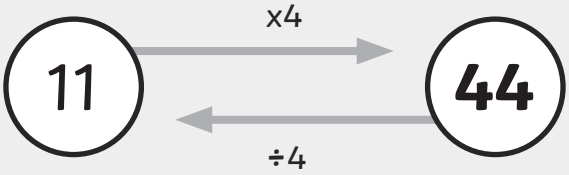

Shahid is thinking of a number. He divides it by 4 and his new number is 11. What number was he first thinking of?

3.

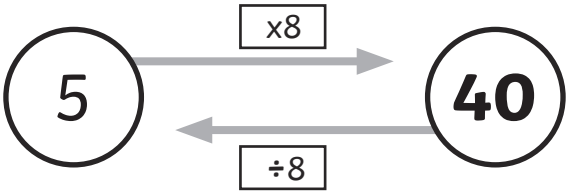

Esme is thinking of a number. She divides it by 8 and her new number is 5. What number was she first thinking of?

4.

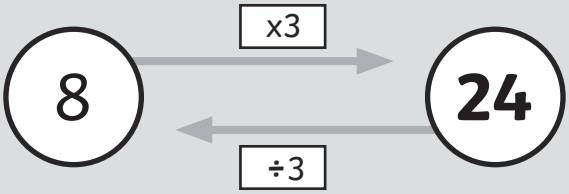

Taylor is thinking of a number. He multiplies it by 3 and his new number is 24. What number was he first thinking of?

5. Levi is thinking of a number. He multiplies it by 8 and his answer is 32. What number was he first thinking of?

4

6. Vivi is thinking of a number. She multiplies it by 3 and her new number is 12. What number was she first thinking of?

36

visit twinkl.com

Deriving Related Multiplication Facts From Known Multiplication Tables

Complete the times tables question on the small lorries then use the answers to complete the associated facts on the big lorries!

1	3 x 4 = 12	3 x 40 = 120	4 x 30 = 120	4 x 3 = 12
2	3 x 6 = 18	3 x 60 = 180	6 x 30 = 180	6 x 3 = 18
3	3 x 7 = 21	3 x 70 = 210	7 x 30 = 210	7 x 3 = 21
4	4 x 4 = 16	4 x 40 = 160	40 x 4 = 160	4 x 4 = 16
5	4 x 7 = 28	40 x 7 = 280	7 x 40 = 280	7 x 4 = 28
6	3 x 8 = 24	3 x 80 = 240	8 x 30 = 240	8 x 3 = 34
7	4 x 9 = 36	4 x 90 = 360	9 x 40 = 360	9 x 4 = 36
8	8 x 5 = 40	8 x 50 = 400	5 x 80 = 400	5 x 8 = 40
9	8 x 9 = 72	8 x 90 = 720	9 x 80 = 720	9 x 8 = 72
10	8 x 6 = 48	8 x 60 = 480	6 x 80 = 480	6 x 8 = 48

visit twinkl.com

Multiplication Missing Numbers

1. 7 × 5 = 35
2. 4 × ☐ = 16
3. 7 × 8 = 56
4. 3 × 6 = 18
5. 5 × 8 = 40
6. 1 × 8 = 8
7. 7 × 4 = 28
8. 8 × 4 = 32
9. 7 × 4 = 28
10. 2 × 11 = 22
11. 3 × 2 = 6
12. 8 × 9 = 72

visit twinkl.com

Multiplication Missing Numbers

13

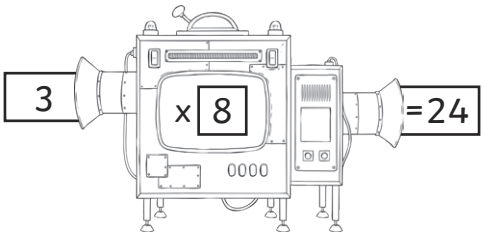

14

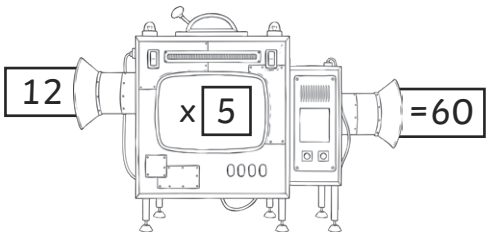

15

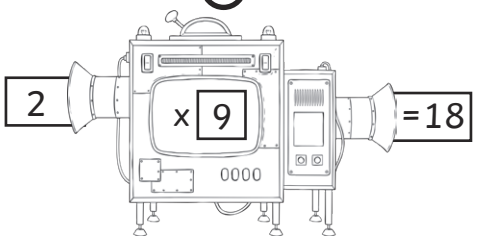

16

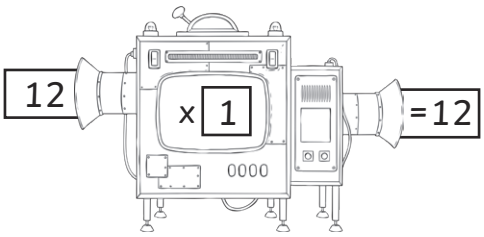

17

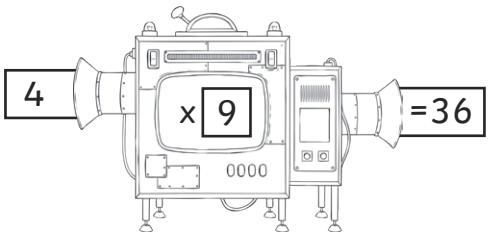

18

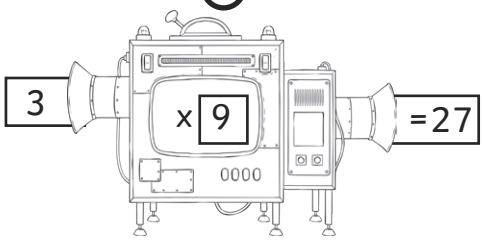

19

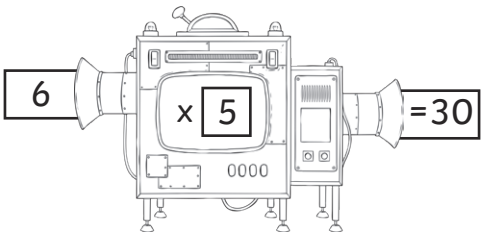

20

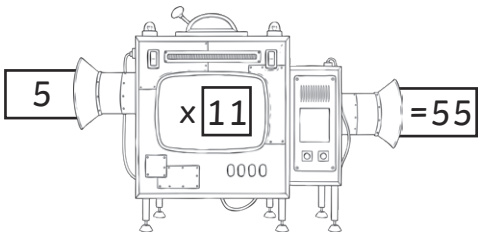

21

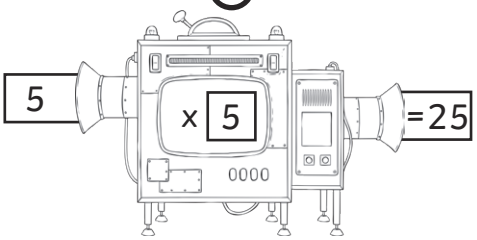

visit twinkl.com

Division Missing Numbers

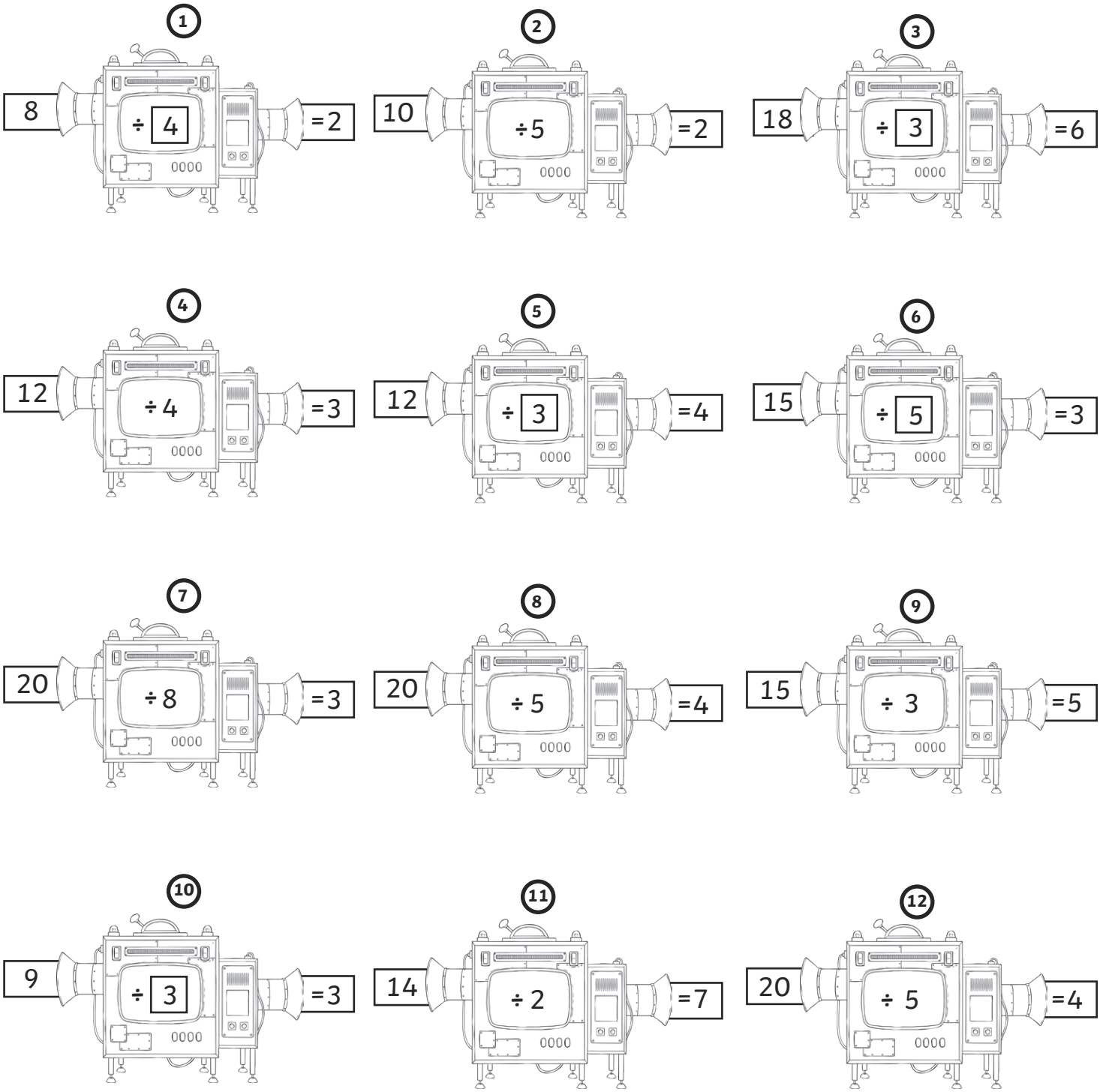

visit twinkl.com

Division Missing Numbers

13

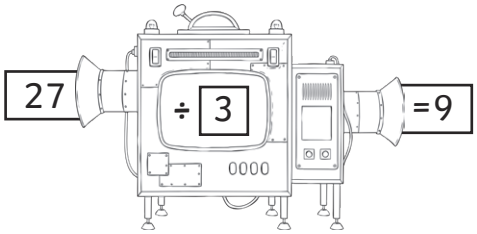

14

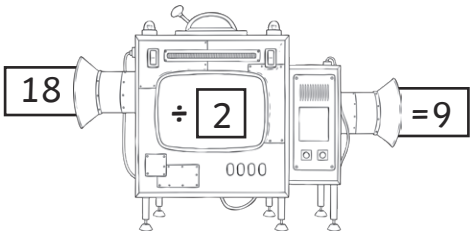

15

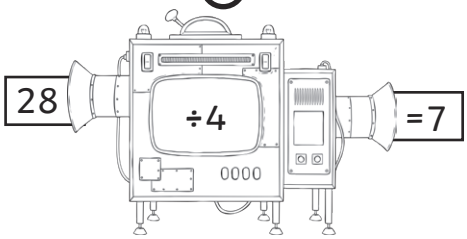

16

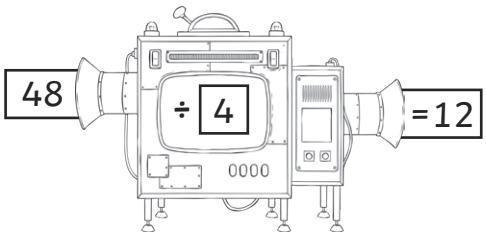

17

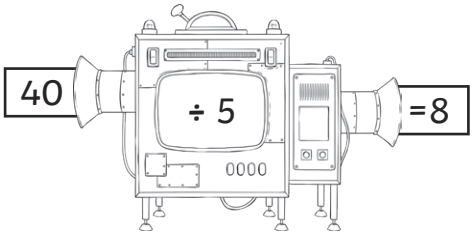

18

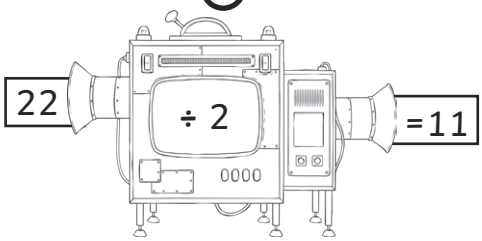

19

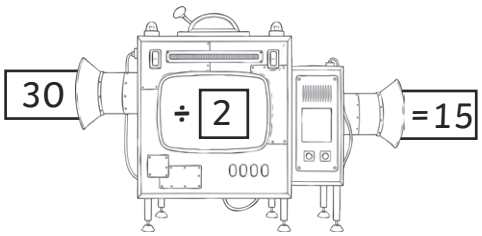

20

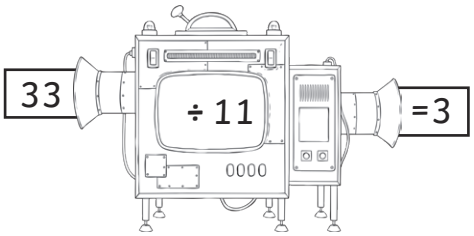

21

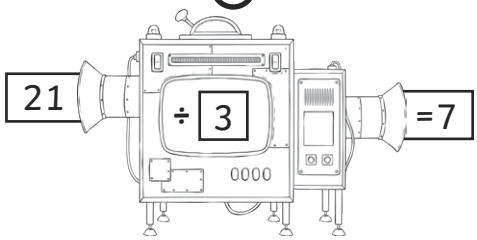

visit twinkl.com

Scaling Problems

1.

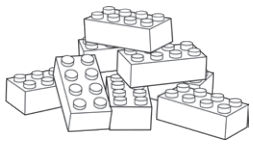

There are three biscuits in a packet. How many are there in seven packets?

Answer: **21**

2.

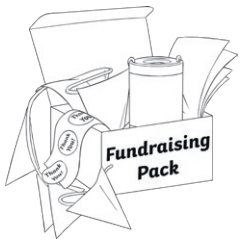

There are six stickers in a pack, how many packs do you need to buy to have 30 stickers?

Answer: **5**

3.

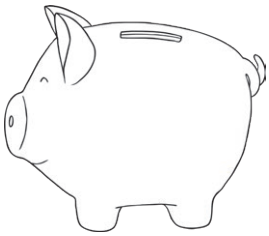

I have eight 5p coins in my money box. How much money do I have?

Answer: **40p**

4.

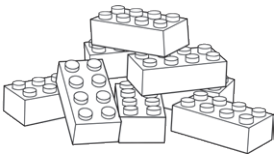

Joe builds a tower which is five bricks tall. Gina builds one four times as high. How many bricks does Gina use?

Answer: **20**

visit twinkl.com

Scaling Problems

5.

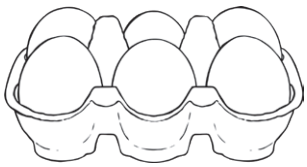

There are six eggs in a box - how man boxes are needed to make 48 eggs?

Answer: **8**

6.

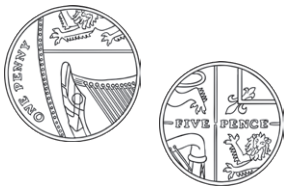

Danyal has a 5p coin, a 2p coin and a 1p coin. Dylan has three times as much. How much does Dylan have?

Answer: **24p**

7.

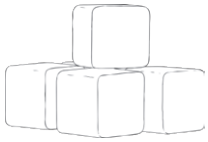

Lisa has four cubes. Ned has double the number of cubes Lisa has. Mina has double the number of cubes that Ned has. How many cubes does everyone have?

Lisa: **4**
Ned: **8**
Mina: **16**

8.

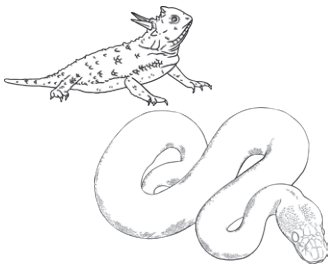

A lizard is four centimetres long. A snake is nine times as long. How long is the snake?

Answer: **36m**

visit twinkl.com

Colour the Division Equation

Can you colour all the lines of three number squares that make a division equation? The line can be in any order but squares must be beside eachother in a column or in a row. Squares can be part of more than one equation.

The example is 15 ÷ 3 = 5 is shown below.

1

15	6	8	60	5	12	1	12
5	1	5	7	16	4	23	12
3	21	4	9	7	3	1	1
8	3	20	10	2	17	16	1
4	1	1	5	3	16	2	8
32	18	9	2	2	4	7	2
25	3	15	3	4	4	4	16
18	6	1	6	9	13	9	14

2

88	10	31	1	41	21	6	27
8	25	23	4	4	7	9	9
11	1	11	9	21	3	9	3
3	15	5	2	10	12	14	24
33	3	55	3	4	4	16	8
4	44	11	2	40	8	5	15
7	8	13	2	5	2	10	20
28	4	7	8	8	4	2	2

3

24	12	2	1	3	7	14	35
21	17	4	9	8	10	2	5
19	20	8	4	32	2	7	7
6	10	2	20	11	5	5	25
5	5	4	5	15	3	1	3
4	2	3	6	2	36	5	2
4	18	9	10	13	12	2	6
16	16	3	27	9	14	12	15

4

14	18	20	2	10	2	15	6
7	17	4	9	8	4	32	23
2	10	5	22	80	14	8	16
11	9	3	9	28	7	4	10
7	90	15	13	8	35	19	24
25	4	2	15	3	5	6	30
21	12	4	5	12	20	20	10
48	6	8	12	4	4	16	3

visit twinkl.com