From a Plant or an Animal?

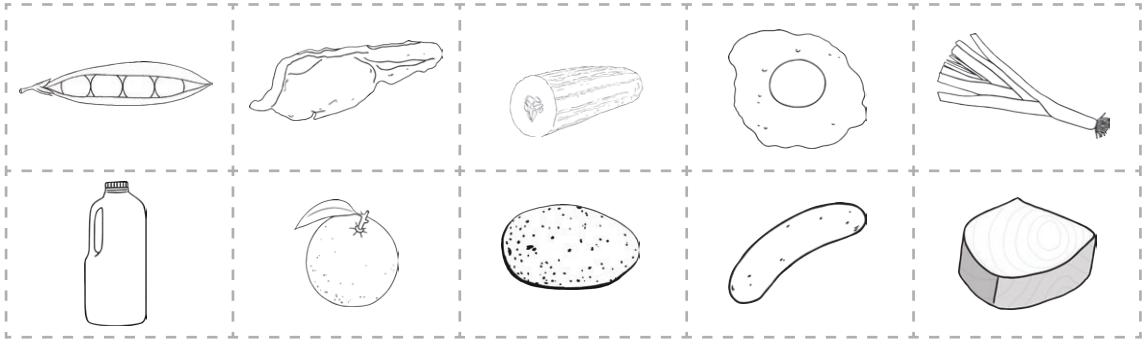

Cut and stick the pictures into the correct circle.

Plant

Animal

visit twinkl.com

From a Plant or an Animal?

Cut and stick the pictures into the correct part of the Venn diagram.

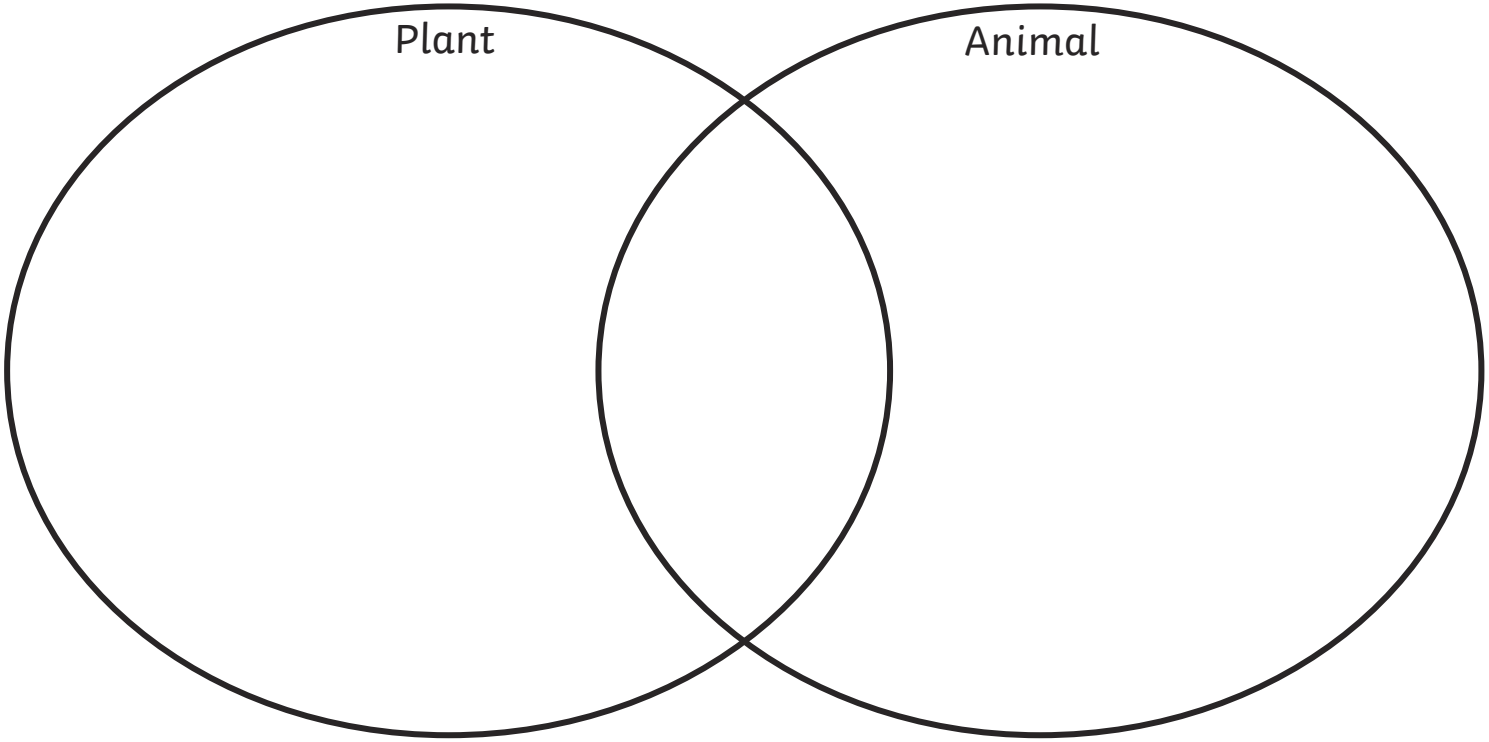

visit twinkl.com

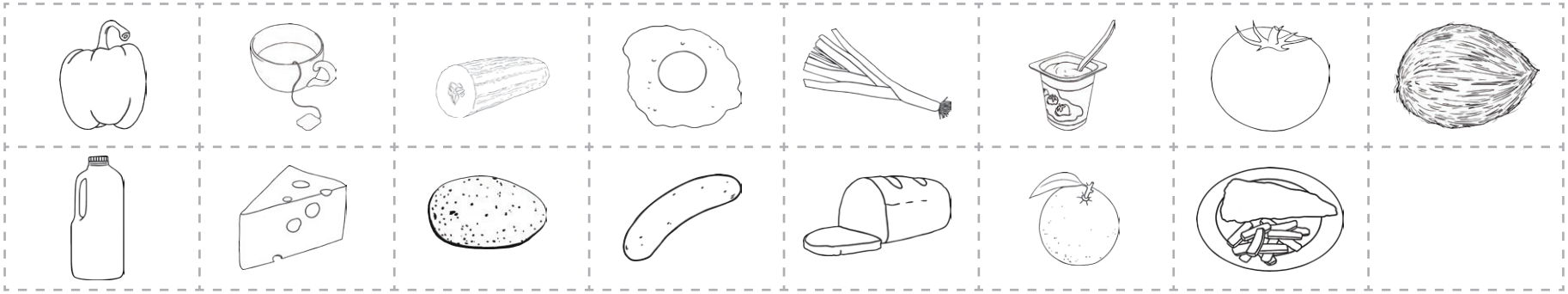

From a Plant or an Animal?

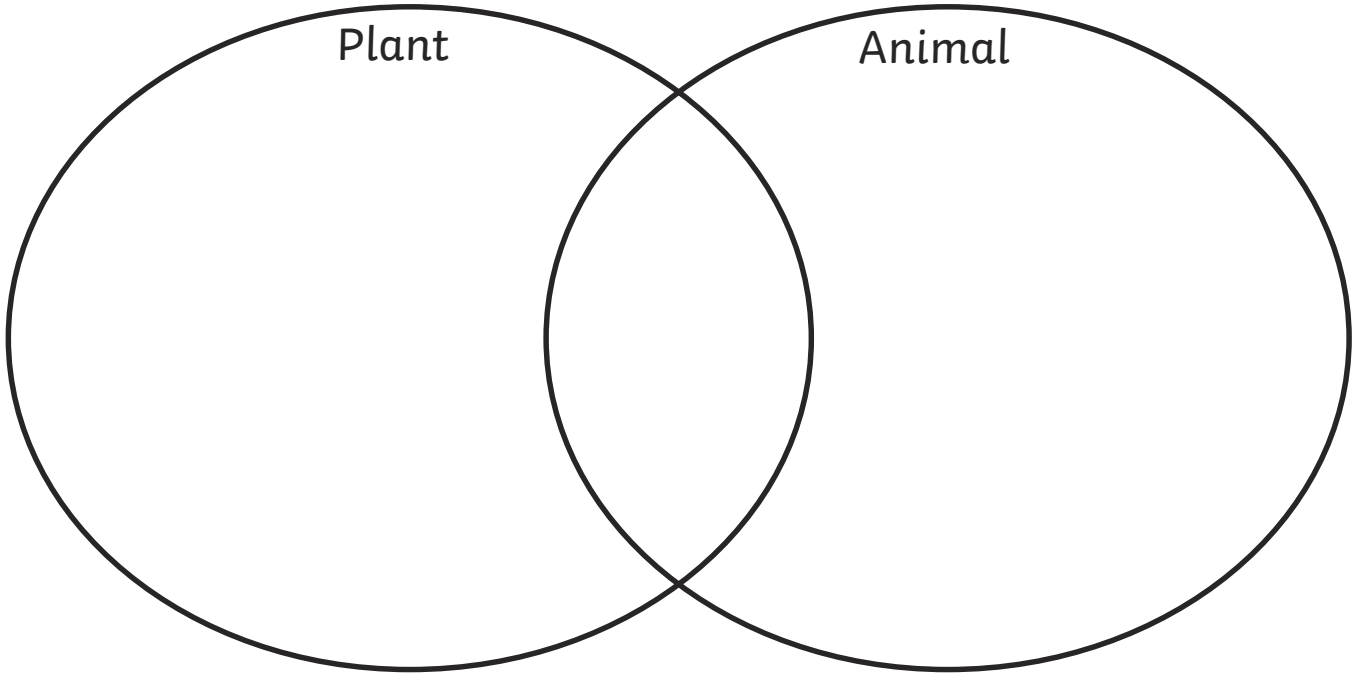

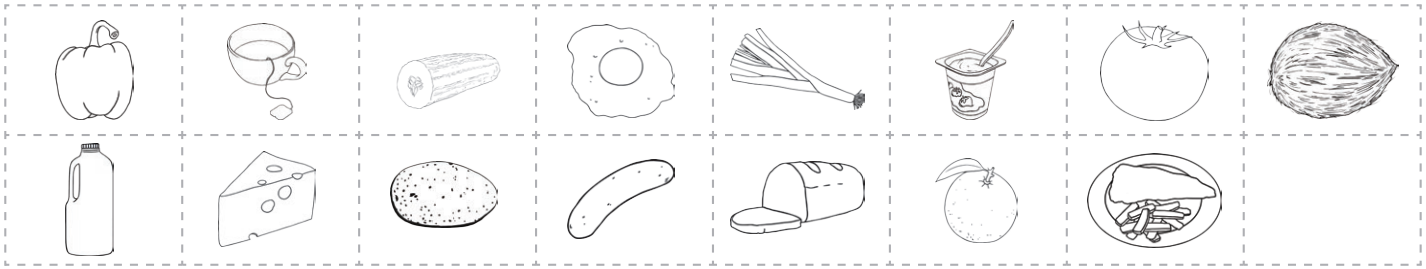

Cut and stick the pictures into the correct part of the Venn diagram then label the food and drink using the word grid.

orange	egg
bread	cheese
leek	tomato
potato	cucumber
sausages	fish and chips
yoghurt	milk
tea	coconut
pepper	

Challenge – Can you think of two things that can't go inside any part of the Venn diagram? Draw or write these two things around the outside of the circles.

visit twinkl.com

From a Plant or an Animal? Answers

Cut and stick the pictures into the correct circle.

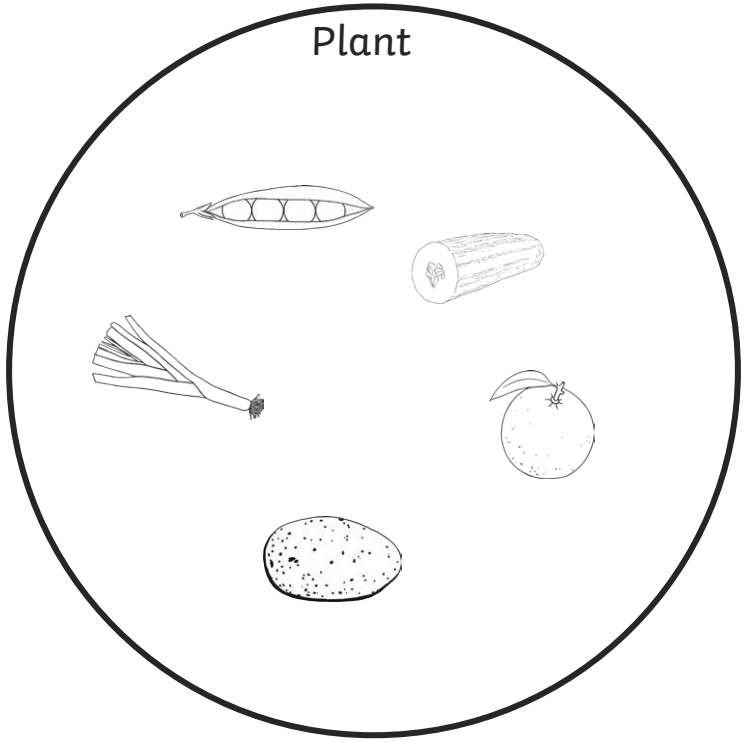

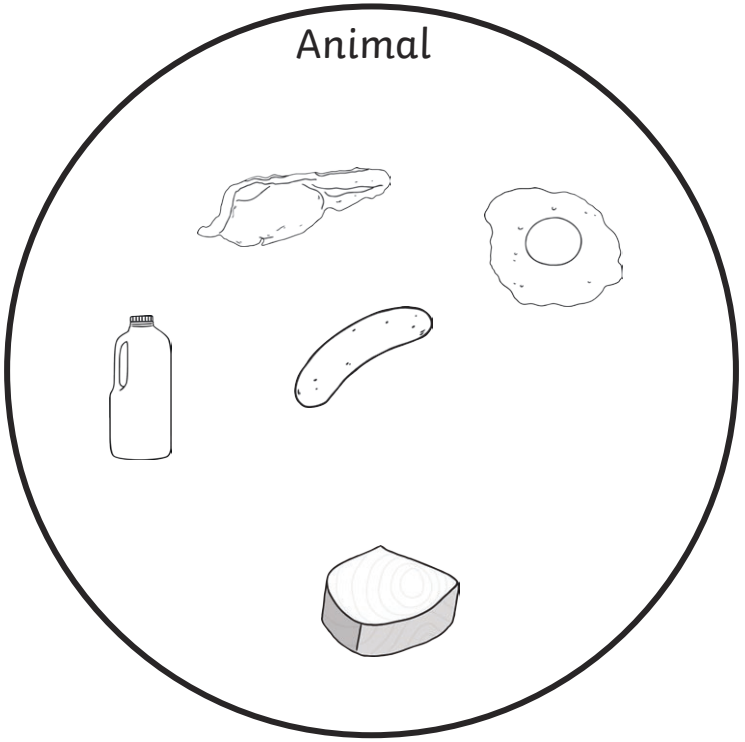

visit twinkl.com

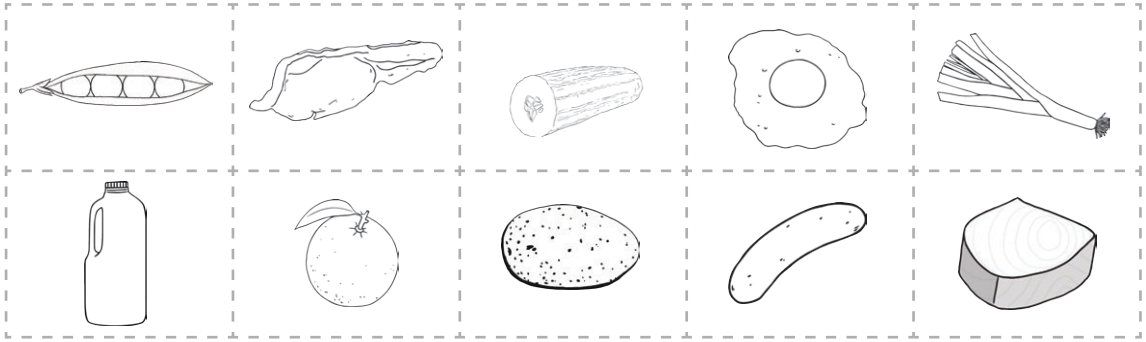

From a Plant or an Animal? Answers

Cut and stick the pictures into the correct part of the Venn diagram.

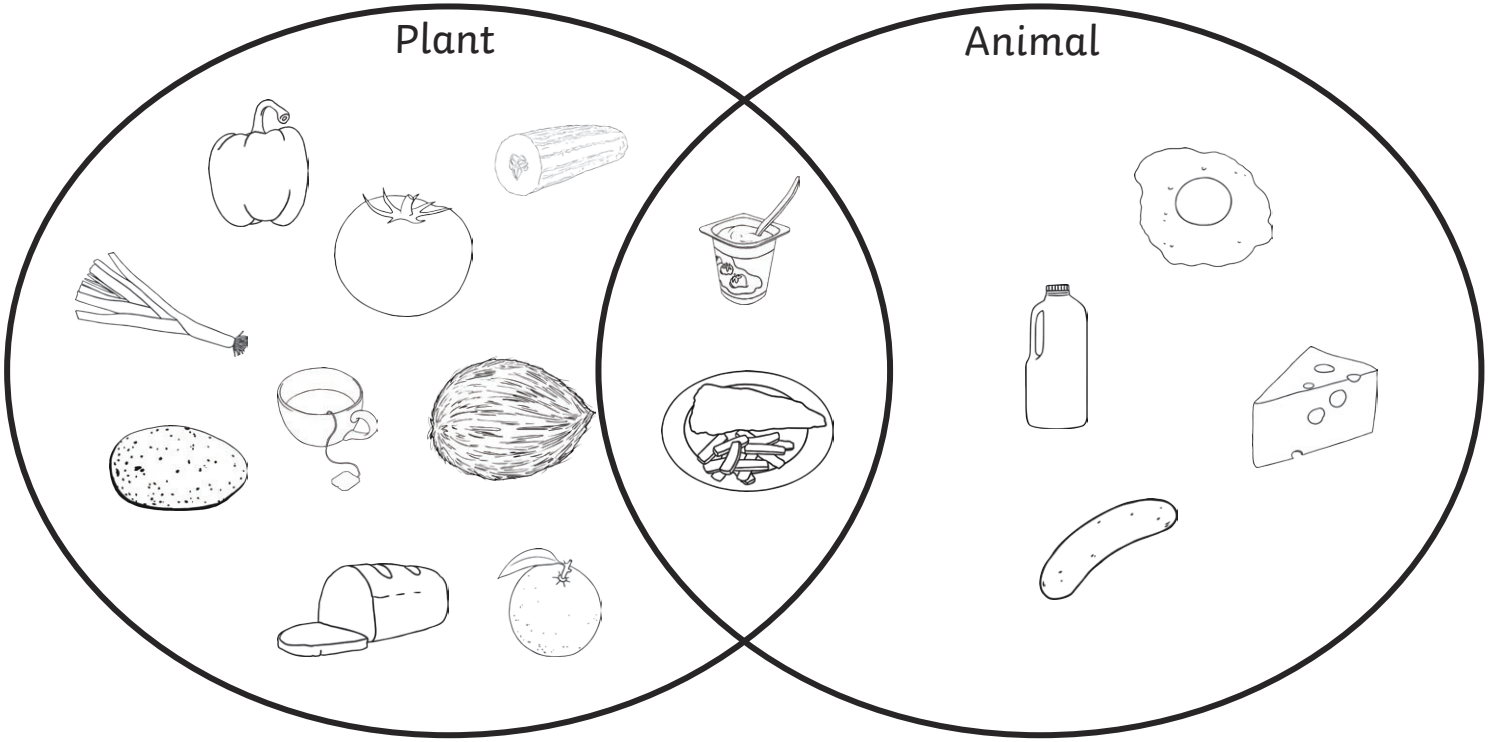

visit twinkl.com

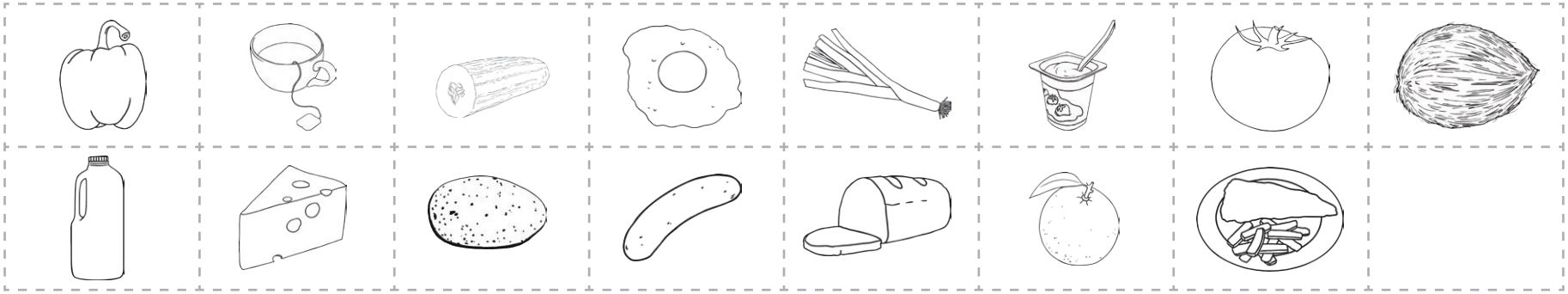

From a Plant or an Animal? Answers

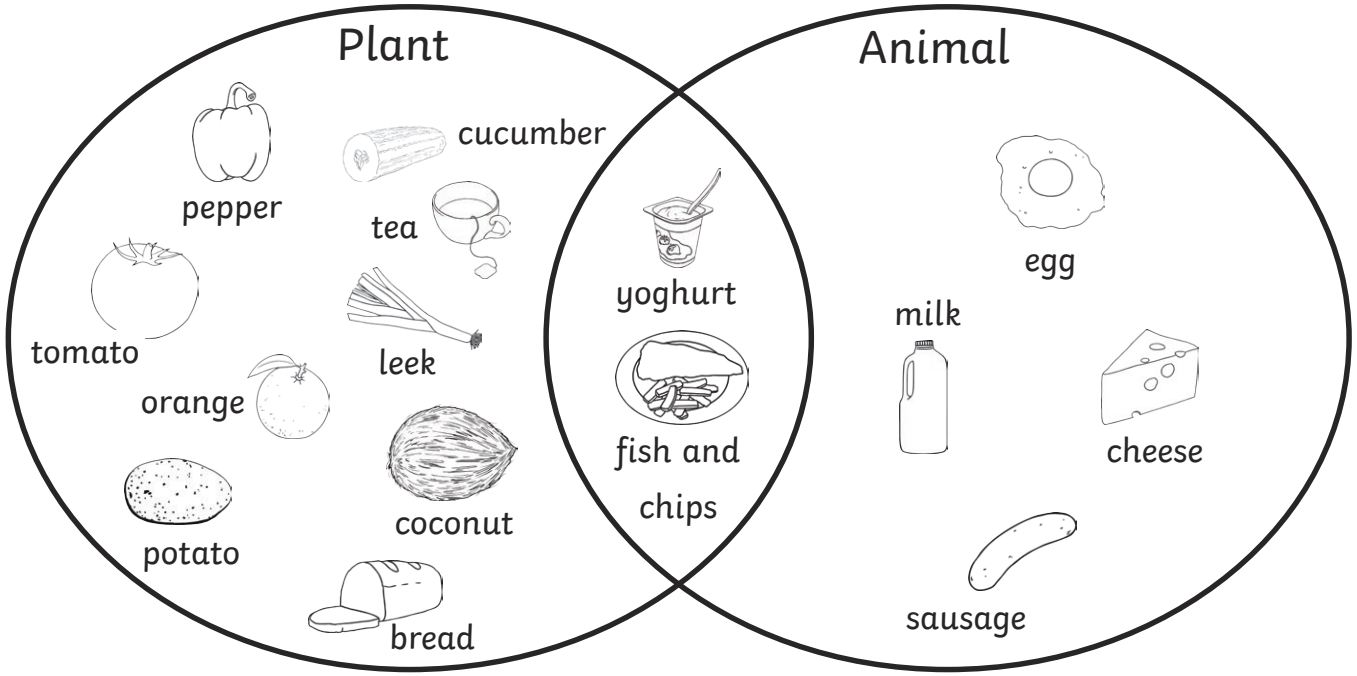

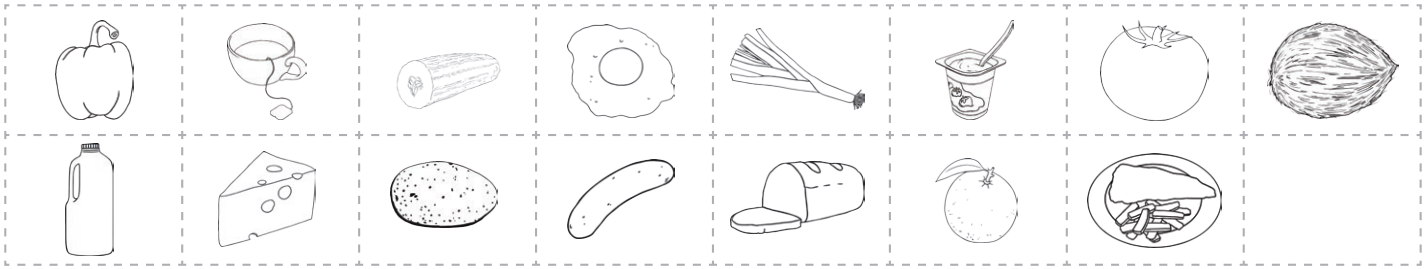

Cut and stick the pictures into the correct part of the Venn diagram then label the food and drink using the word grid.

orange	egg
bread	cheese
leek	tomato
potato	cucumber
sausages	fish and chips
yoghurt	milk
tea	coconut
pepper	

Challenge – Can you think of two things that can't go inside any part of the Venn diagram? Draw or write these two things around the outside of the circles.

visit twinkl.com