Year 3 Maths Number and Place Value Workbook

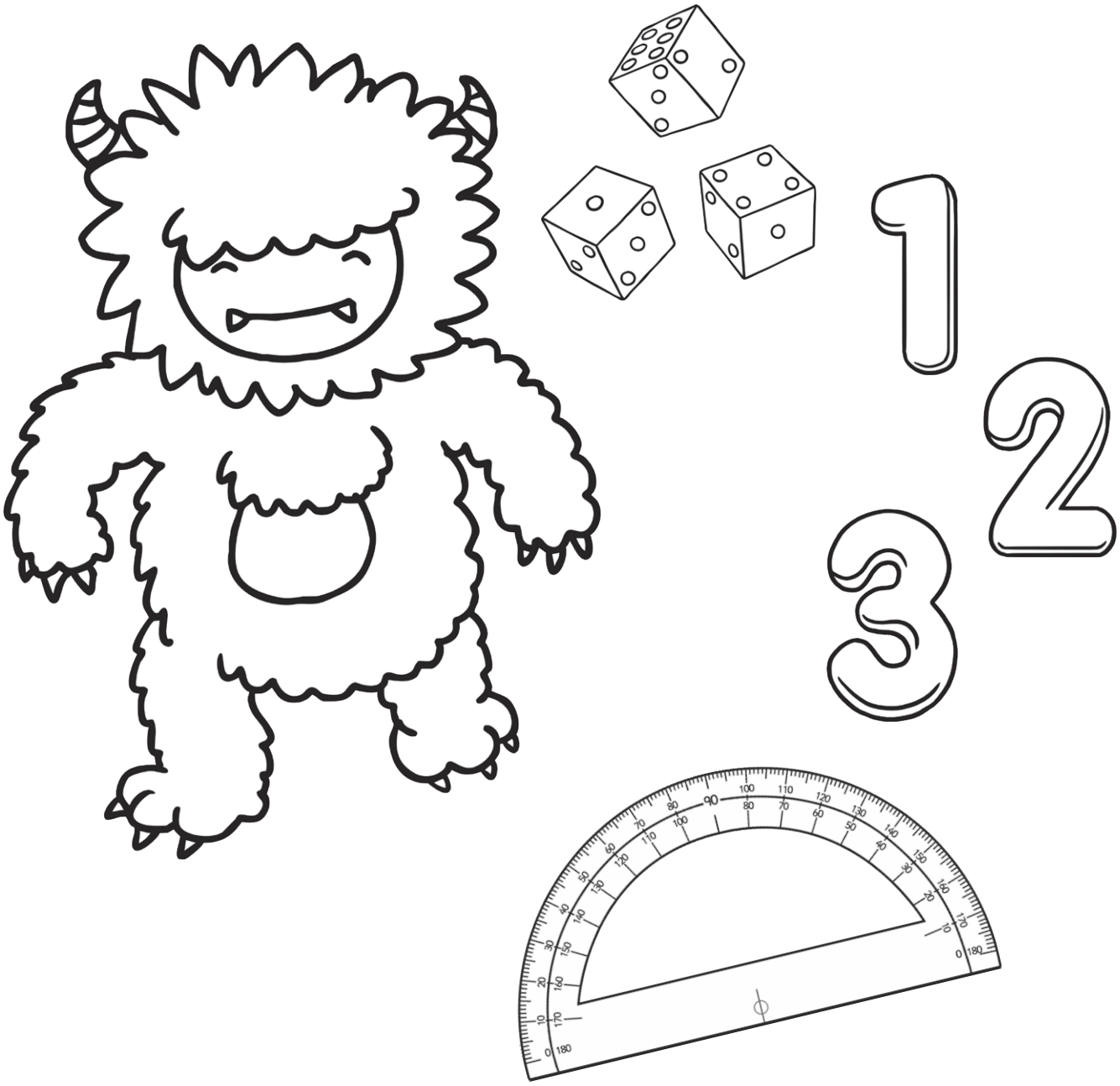

visit twinkl.com

Home Learning Year 3 Maths Workbook Pack

Year 3 Programme of Study - Number and Place Value

Statutory Requirements	Worksheet	Page Number	Notes
Count from 0 in multiples of 4, 8, 50 and 100; find 10 or 100 more or less than a given number	Counting in 4s, 8s, 50s and 100s worksheet. 10 More 10 Less Worksheet 100 More 100 Less Robots Activity Sheets 1, 2 and 3	3 - 7	
Compare and order numbers up to 1000	Ordering Numbers to 1000 Worksheet 1 and 2	8 - 9	
Identify, represent and estimate numbers using different representations	Estimate Addition Calculations Worksheet Estimate Subtraction Calculation Worksheet Estimate on 0-1000 Number Line Worksheet Estimate on Different Number Lines Worksheet	10 - 13	
Read and write numbers up to 1000 in numerals and in words	Writing Numbers in Words	14 - 16	

visit twinkl.com

Counting in 4s, 8s, 50s and 100s

Complete the following sequences:

a) ___ 8 12 16 20 ___

b) 64 56 ___ 40 ___ 24

c) ___ 100 150 200 ___ 300

d) 900 ___ ___ 600 500 400

e) 56 ___ 64 68 ___ 76

f) ___ 64 56 ___ 40 32

g) 350 400 ___ 500 ___ 600

h) 1100 ____ ____ 800 700 600

i) ___ ___ 84 80 76 72

j) 80 88 ___ ____ 112 120

Continue the following sequences:

k) 4 8 12 ___ ___ ___ ___ ___ ___ ___ ___ ___ ___ ___

l) 8 16 24 ___ ___ ___ ___ ___ ___ ___ ___ ___ ___ ___

m) 50 100 150 ___ ___ ___ ___ ___ ___ ___ ___ ___ ___ ___

n) 100 200 300 ___ ___ ___ ___ ___ ___ ___ ___ ___ ___ ___

o) 80 84 88 ___ ___ ___ ___ ___ ___ ___ ___ ___ ___ ___

p) 1250 1200 1150 ___ ___ ___ ___ ___ ___ ___ ___ ___ ___ ___

q) 144 136 128 ___ ___ ___ ___ ___ ___ ___ ___ ___ ___ ___

r) 1500 1400 1300 ___ ___ ___ ___ ___ ___ ___ ___ ___ ___ ___

s) 124 120 116 ___ ___ ___ ___ ___ ___ ___ ___ ___ ___ ___

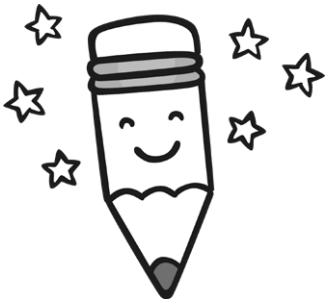

Challenge

Explain the relationship between counting in 4s and 8s and compare this to the relationship between counting in 50s and 100s.

visit twinkl.com

1. Can you fill in the missing numbers in these pieces snipped from number squares? Don't forget you can have number squares that are bigger than 0-100

1.

	36	
45	46	

2.

16	17	

3.

62		64

4.

	42	

5.

	88	

6.

	103	

7.

	146	

8.

	204	

2. Look at the amounts these children have saved. How much would they have if they spent £10 or if they saved £10 more?

1.

- £10	£37	+ £10

2.

	£13	

3.

	£48	

4.

	£93	

5.

	£109	

6.

	£131	

7.

	£10	

8.

	£198	

visit twinkl.com

100 More and 100 Less Worksheet 1

Can you find 100 more than and 100 less than the number in the robot's tummy?

E.g.

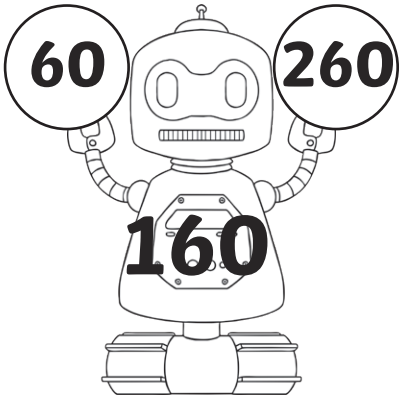

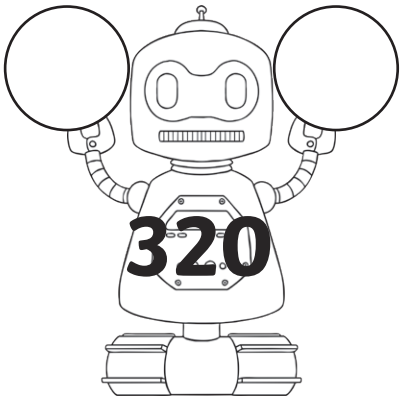

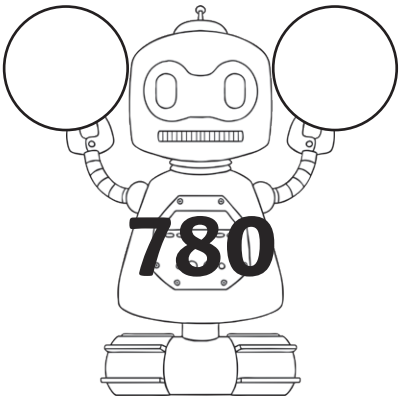

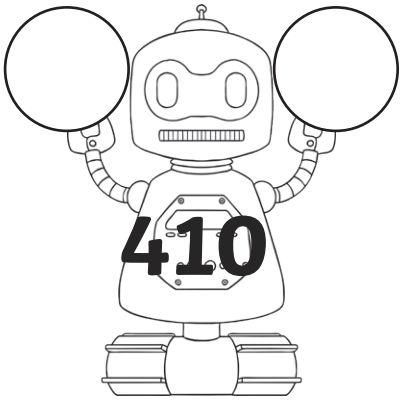

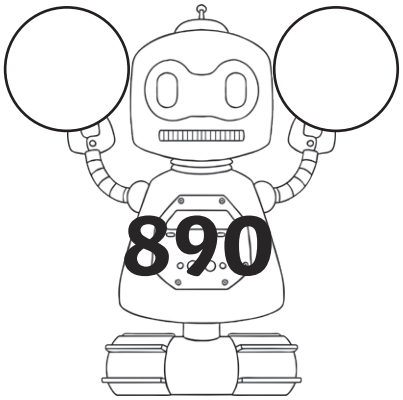

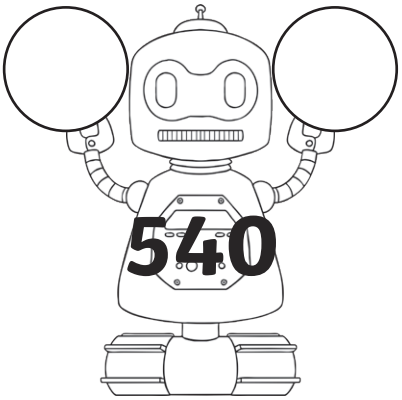

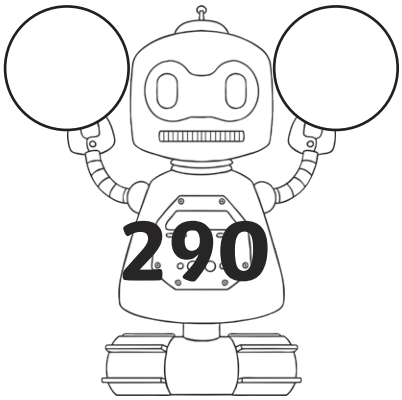

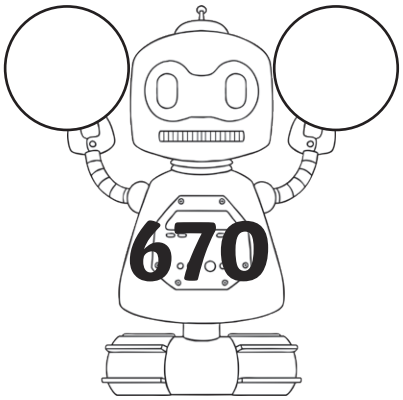

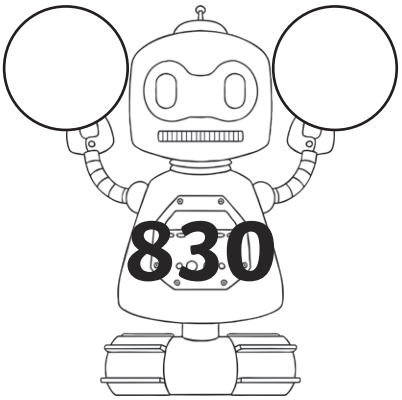

visit twinkl.com

100 More and 100 Less Worksheet 2

Can you find 100 more than and 100 less than the number in the robot's tummy?

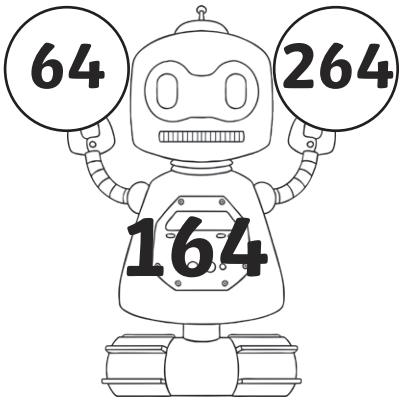

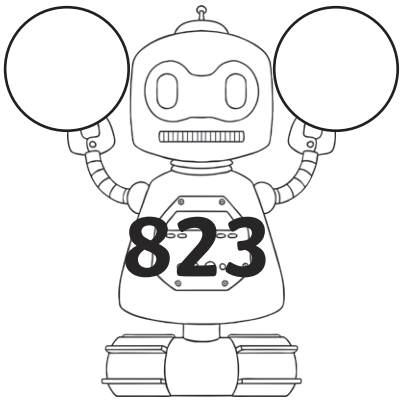

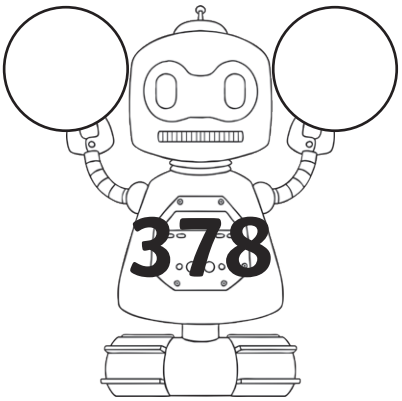

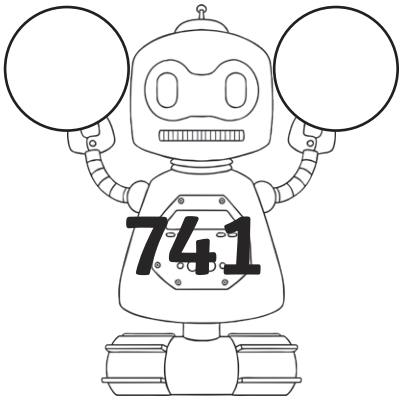

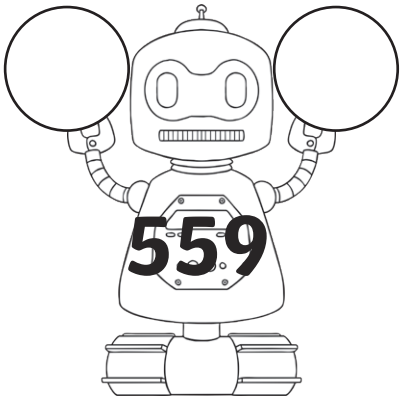

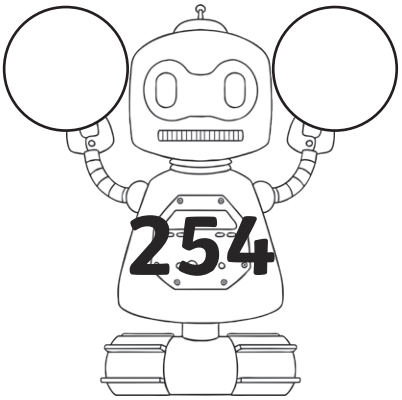

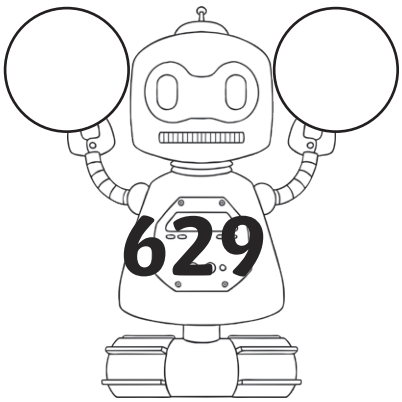

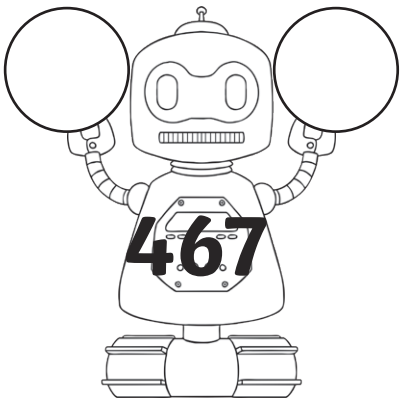

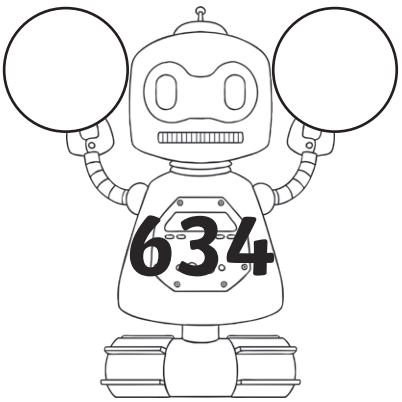

E.g.

visit twinkl.com

100 More and 100 Less Worksheet 3

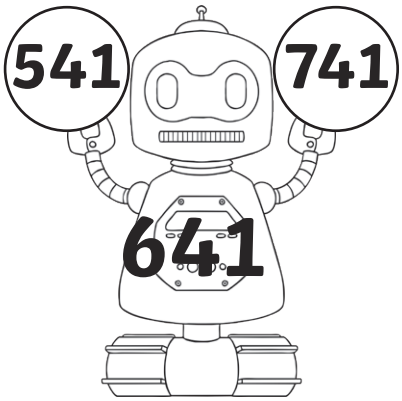

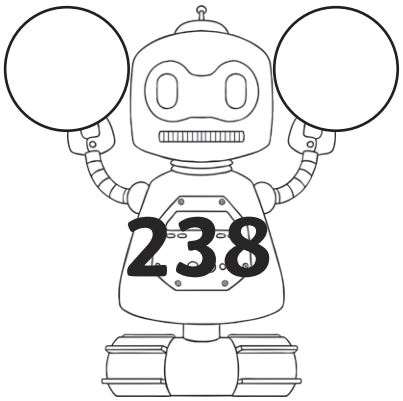

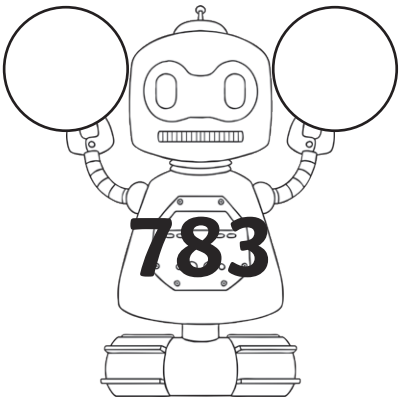

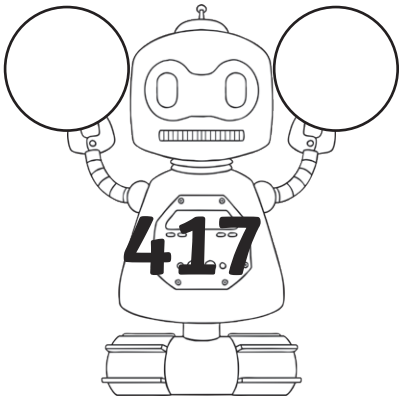

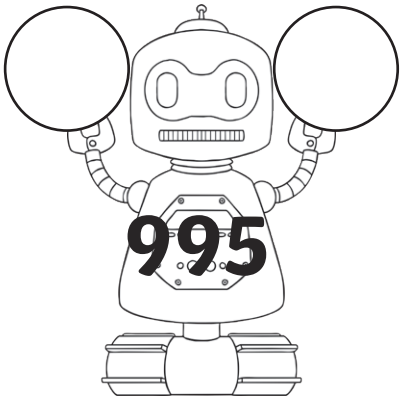

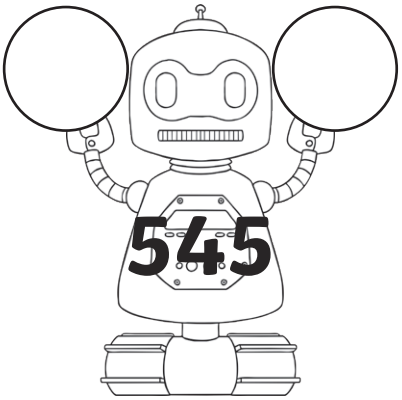

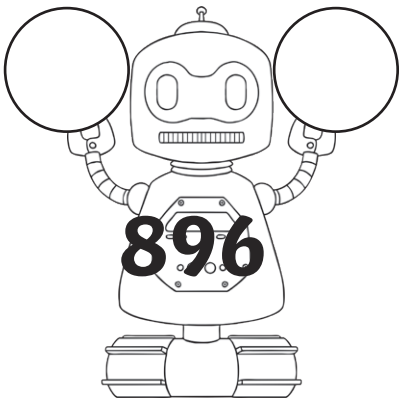

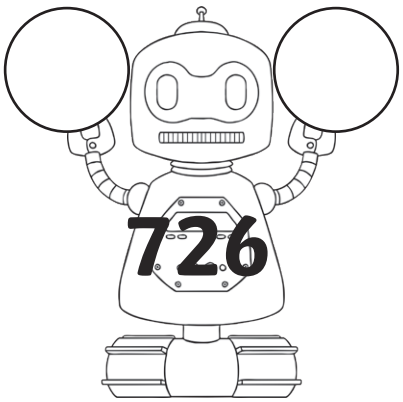

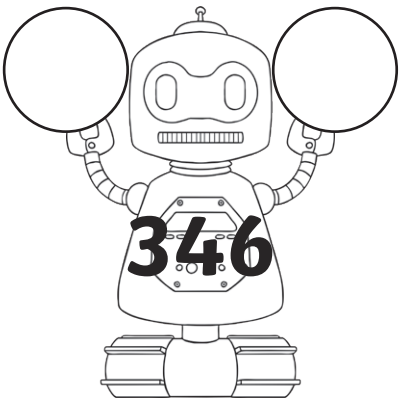

Can you find 100 more than and 100 less than the number in the robot's tummy?

E.g.

visit twinkl.com

Ordering numbers to 1000 Worksheet 1

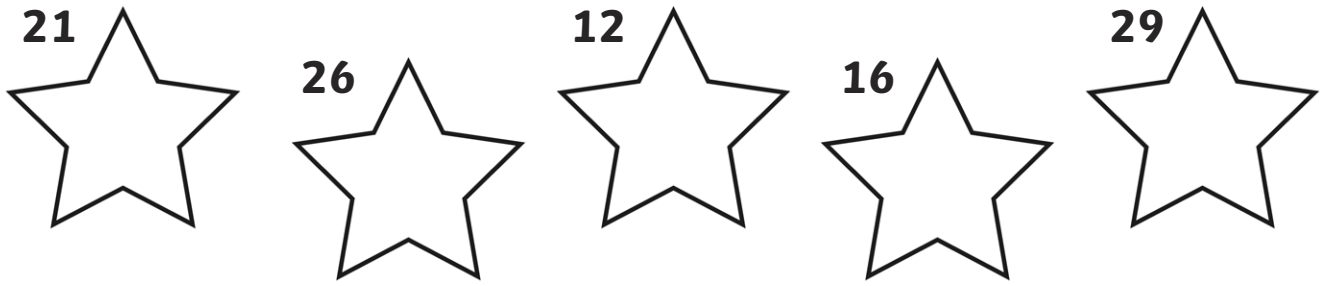

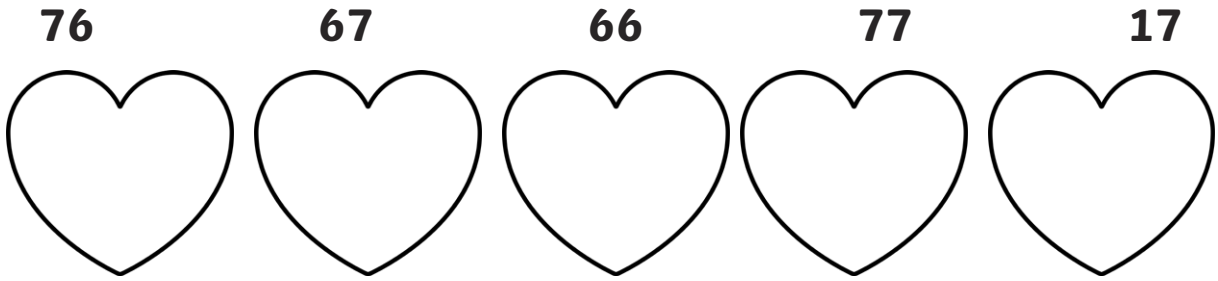

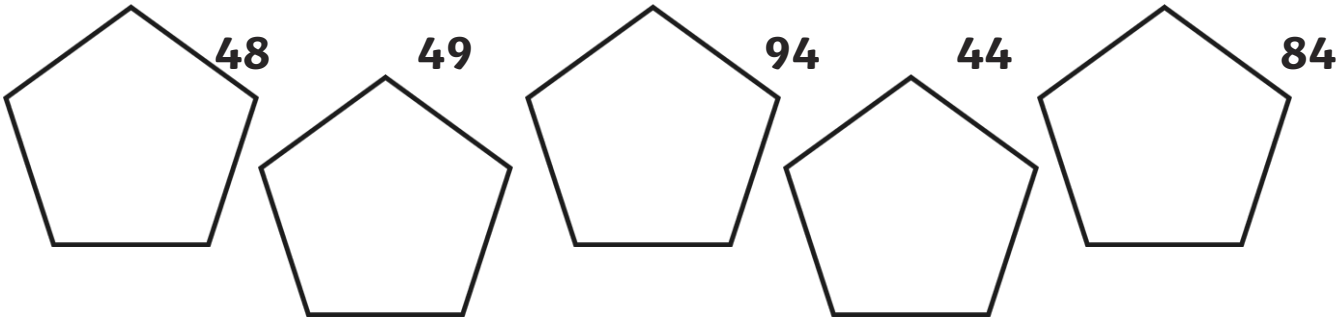

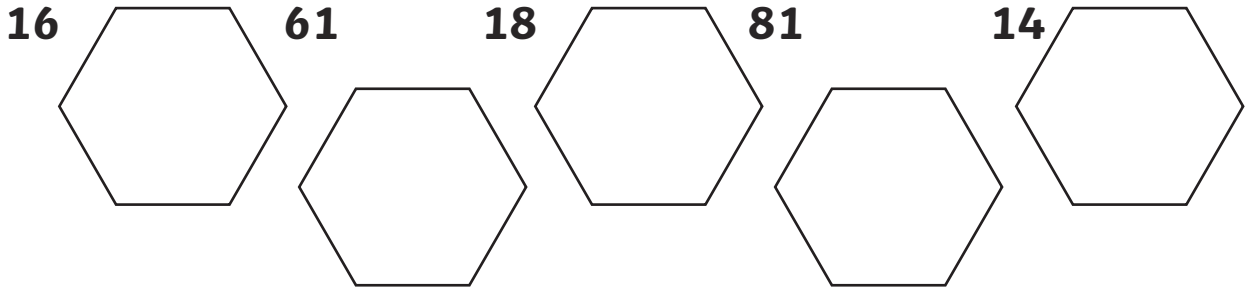

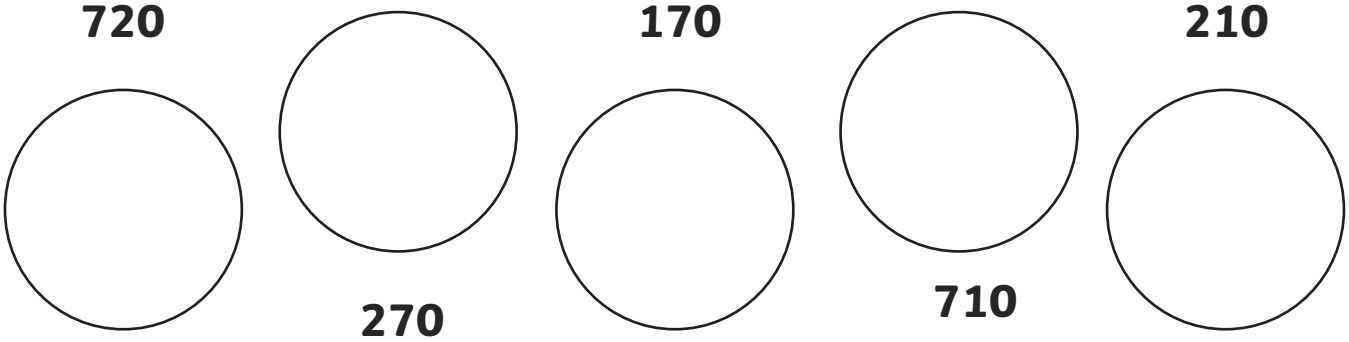

Fill in the spaces below with the numbers in order from smallest to largest.

visit twinkl.com

Ordering numbers to 1000 Worksheet 2

Fill in the spaces below with the numbers in order from smallest to largest.

212 221 202 201 222

675 576 567 657 756

902 912 921 919 909

621 602

612 532 512

369 963 693

936 396

visit twinkl.com

Estimating Addition Calculations

1. Which of these calculations give an answer of about 50? 34 + 17 13 + 45 28 + 31 45 + 18	2. Which of these calculations give an answer of about 60? 37 + 23 31 + 16 17 + 53 39 + 29	3. Which of these calculations give an answer of about 80? 72 + 25 47 + 31 29 + 32 35 + 27
4. Which of these calculations give an answer of about 100? 87 + 26 14 + 98 82 + 17 45 + 67	5. Which of these calculations give an answer of about 120? 84 + 23 46 + 76 98 + 32 53 + 56	6. Which of these calculations give an answer of about 150? 76 + 77 63 + 76 125 + 41 95 + 43
7. Which of these calculations give an answer of about 200? 120 + 60 50 + 180 130 + 70 140 + 160	8. Which of these calculations give an answer of about 300? 150 + 175 205 + 90 105 + 175 75 + 220	9. Which of these calculation give an answer of about 400? 234 + 129 294 + 76 301 + 102 241 + 156
10. Which of these calculations give an answer of about 110? 87 + 26 14 + 98 82 + 17 45 + 67	11. Which of these calculations give an answer of about 250? 124 + 221 113 + 135 26 + 231 175 + 55	12. Which of these calculations give an answer of about 350? 237 + 114 290 + 98 104 + 216 98 + 228
13. Which of these calculations give an answer of about 500? 245 + 275 135 + 450 285 + 180 345 + 160	14. Which of these calculations give an answer of about 750? 534 + 220 235 + 480 150 + 563 378 + 330	15. Which of these calculations give an answer of about 1000? 901 + 156 139 + 786 456 + 553 782 + 214

visit twinkl.com

Estimating Subtraction Calculations

1. Which of these calculations give an answer of about 10? 34 - 23 64 - 45 27 - 12 98 - 77	2. Which of these calculations give an answer of about 20? 45 - 18 39 - 29 37 - 16 31 - 17	3. Which of these calculations give an answer of about 30? 92 - 54 31 - 12 37 - 16 76 - 47
4. Which of these calculations give an answer of about 40? 77 - 26 114 - 98 87 - 46 45 - 17	5. Which of these calculations give an answer of about 50? 84 - 23 124 - 76 98 - 32 53 - 11	6. Which of these calculations give an answer of about 60? 76 - 17 63 - 11 125 - 54 95 - 43
7. Which of these calculations give an answer of about 70? 120 - 60 250 - 180 130 - 70 200 - 160	8. Which of these calculations give an answer of about 80? 150 - 75 205 - 120 220 - 150 300 - 220	9. Which of these calculation give an answer of about 90? 234 - 129 294 - 213 301 - 102 241 - 153
10. Which of these calculations give an answer of about 100? 324 - 221 113 - 35 226 - 31 175 - 55	11. Which of these calculations give an answer of about 150? 237 - 114 290 - 98 404 - 216 380 - 228	12. Which of these calculations give an answer of about 200? 490 - 265 431 - 239 835 - 670 496 - 267
13. Which of these calculations give an answer of about 250? 345 - 98 513 - 245 268 - 31 459 - 181	14. Which of these calculations give an answer of about 350? 934 - 627 513 - 135 428 - 231 465 - 112	15. Which of these calculations give an answer of about 500? 934 - 427 613 - 145 728 - 231 1045 - 518

visit twinkl.com

Estimate on 0 - 1000 Number Line Worksheet

a) 459

0 **1000**

b) 213

0 **1000**

c) 987

0 **1000**

d) 753

0 **1000**

e) 289

0 **1000**

f) 672

0 **1000**

g) 31

0 **1000**

h) 814

0 **1000**

visit twinkl.com

Estimate on Different Number Lines Worksheet

a) 743

500 **1000**

b) 857

700 **1000**

c) 387

300 **500**

d) 198

100 **300**

e) 449

200 **500**

f) 576

500 **700**

g) 610

450 **650**

h) 841

750 **900**

visit twinkl.com

Writing Numbers in Words

Write the following numbers in words:

243	**Two hundred and forty-three**
567	
785	
391	
669	
402	
513	
699	
840	
709	
112	
590	
519	
101	

visit twinkl.com

Writing Numbers in Words

Write the following words into numbers:

Three hundred and forty-six	**346**
Six hundred and thirty-nine	
Nine hundred and thirteen	
Seven hundred and twenty-eight	
Four hundred and six	
Nine hundred and thirty	
One hundred and four	
Five hundred and thirty-five	
Two hundred and twenty-two	
Four hundred and sixty	
Eight hundred and seventy-eight	
Nine hundred and ninety-one	
One hundred and ninety-nine	
Five hundred and fifteen	

visit twinkl.com

Writing Numbers in Words

Write the following words into numbers and numbers into words:

	561
	902
Two hundred and fourteen	
Six hundred and fifty-nine	
	327
Four hundred and twelve	
Eight hundred and eight	
	880
	660
Six hundred and sixteen	
	779
Three hundred and thirty-seven	
	819
Seven hundred and forty	

visit twinkl.com